Cykelhjulet

At forkorte og forlænge brøker

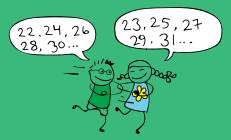

$\frac{1}{10}$	$\frac{8}{20}$	$\frac{8}{10}$
$\frac{3}{30}$	$\frac{20}{50}$	$\frac{4}{5}$
$\frac{6}{60}$	$\frac{5}{10}$	$\frac{16}{20}$

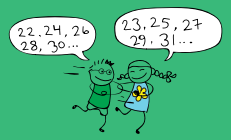

$\frac{9}{90}$	$\frac{15}{30}$	$\frac{32}{40}$
$\frac{2}{10}$	$\frac{25}{50}$	$\frac{9}{10}$
$\frac{1}{5}$	$\frac{30}{60}$	$\frac{18}{20}$

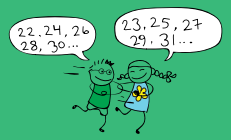

$\frac{2}{20}$	$\frac{6}{10}$	$\frac{27}{30}$
$\frac{1}{4}$	$\frac{3}{5}$	$\frac{45}{50}$
$\frac{3}{10}$	$\frac{18}{30}$	$\frac{10}{10}$

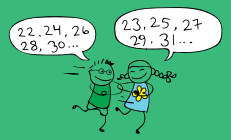

$\frac{6}{20}$	$\frac{6}{10}$	$\frac{24}{40}$
$\frac{30}{30}$	$\frac{15}{50}$	$\frac{7}{10}$
$\frac{50}{50}$	$\frac{24}{80}$	$\frac{14}{20}$

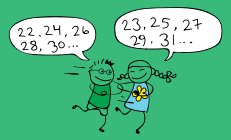

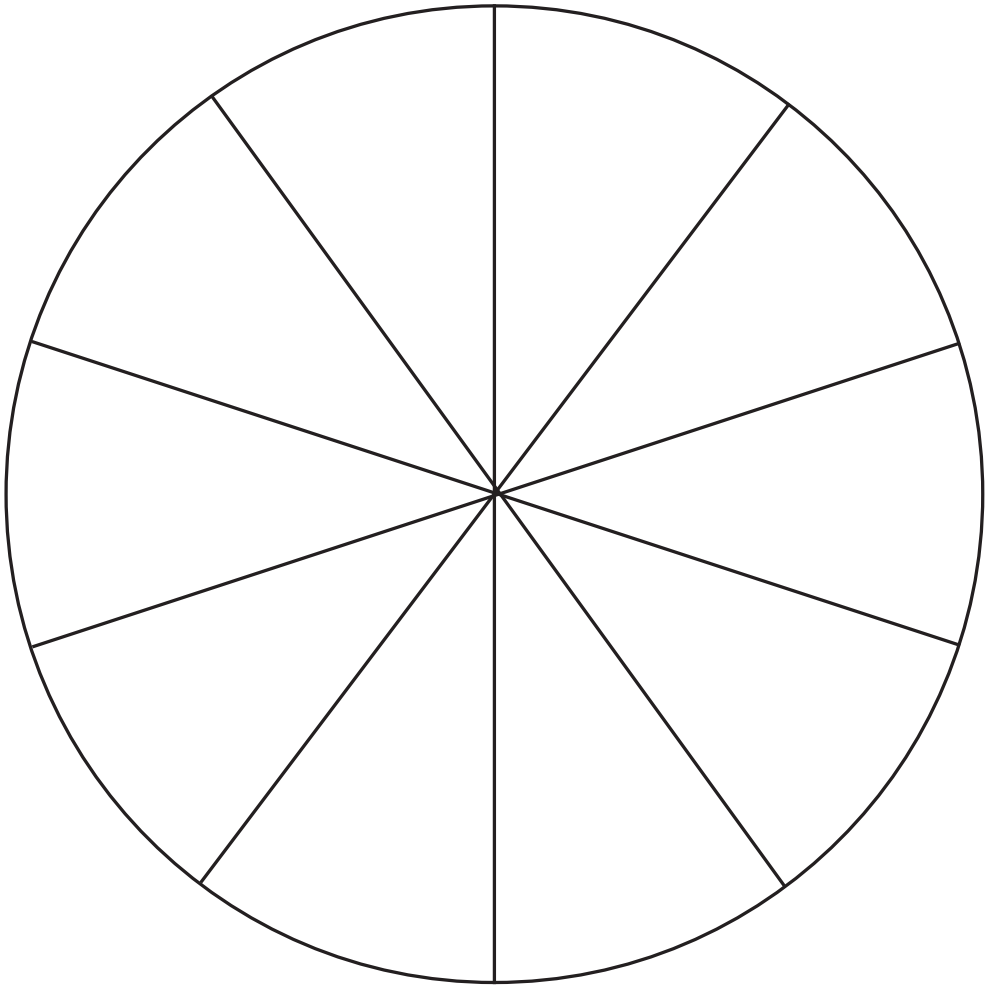

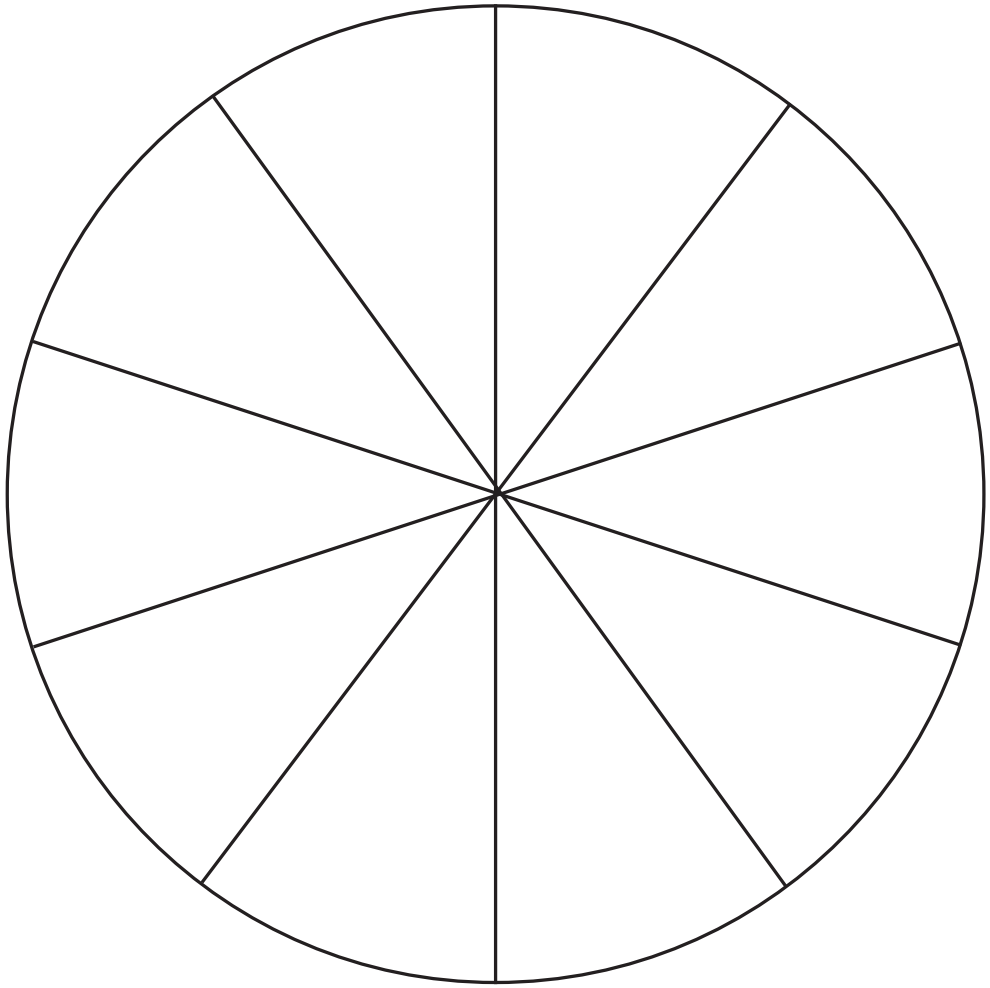

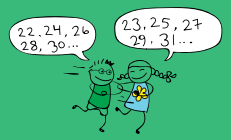

$\frac{80}{80}$	$\frac{4}{10}$	$\frac{28}{40}$
$\frac{2}{5}$	$\frac{49}{70}$	$\frac{8}{25}$

22, 24, 26
28, 30...
23, 25, 27
29, 31...

Cykelhjulet

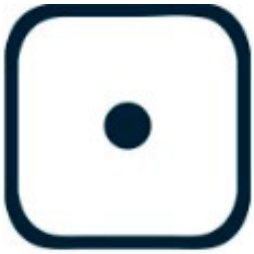	**Ryk 1 kegle frem og** **løs en opgave**
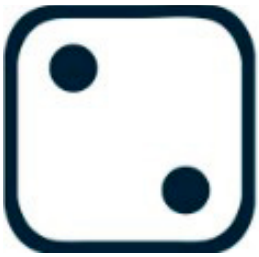	**Lav 2 sprællemænd** 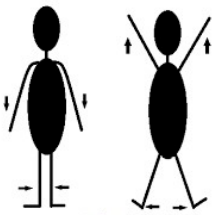
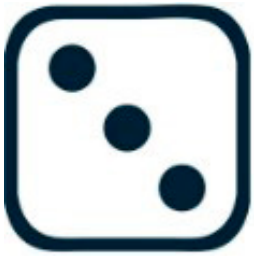	**Ryk 3 kegler TILBAGE og** **løs en opgave**
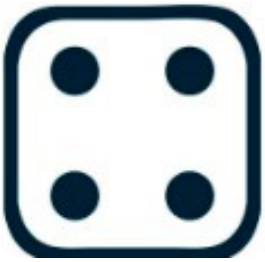	**Lav 4 ”high fives” med hænder og fødder** 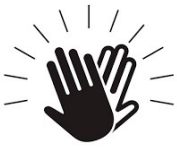
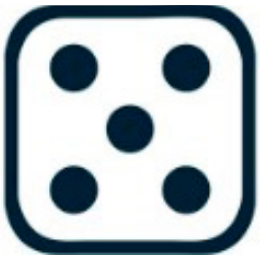	**Ryk 5 kegler frem og** **løs en opgave**
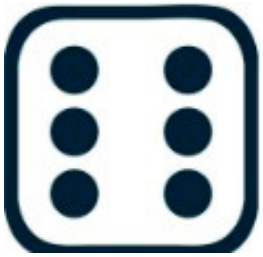	**Tabt tur** 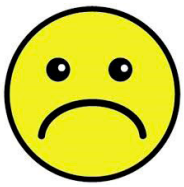

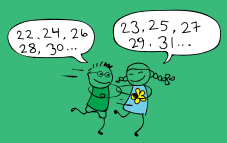

Cykelhjulet

At lægge sammen, trække fra, gange og dele

Plusstykker - niveau 1.

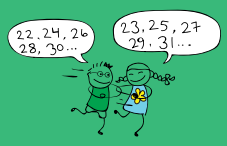

1 + 5	1 + 7
1 + 9	2 + 4
2 + 6	2 + 8
3 + 3	3 + 5
3 + 7	3 + 9

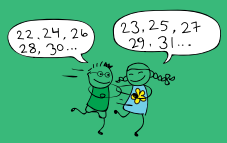

4 + 5	4 + 7
4 + 9	5 + 6
5 + 8	6 + 6
6 + 8	7 + 8
8 + 8	9 + 9

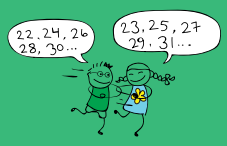

1 + 6	1 + 8
2 + 3	2 + 5
2 + 7	2 + 9
3 + 4	3 + 6
3 + 8	4 + 4

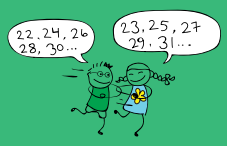

4 + 6	4 + 8
5 + 5	5 + 7
5 + 9	6 + 7
6 + 9	7 + 7
7 + 9	8 + 9

Plusstykker - niveau 2.

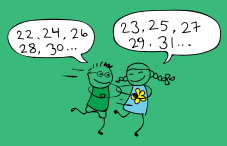

37+26	46+36
28+41	2+34
34+22	9+35
7+19	32+15
31+18	22+46

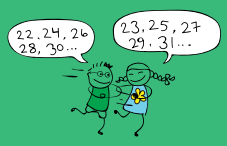

35+32	27+44
41+14	34+8
14+10	21+24
38+9	11+20
29+24	3+18

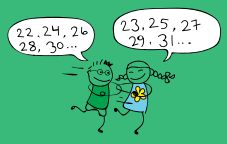

35+5	23+18
8+38	46+47
7+36	23+10
45+1	36+29
36+16	28+27

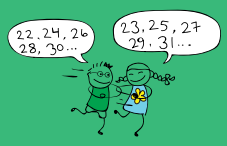

42+46	48+41
15+29	22+8
39+42	12+39
19+11	5+15
19+11	5+15
10+39	27+36

Minusstykker - niveau 1.

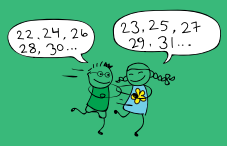

9 - 8 =	9 - 6 =
9 - 4 =	9 - 1 =
8 - 7 =	8 - 5 =
8 - 3 =	8 - 1 =
7 - 6 =	7 - 4 =

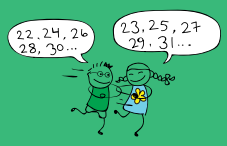

7 - 2 =	6 - 6 =
6 - 4 =	6 - 1 =
5 - 4 =	5 - 2 =
4 - 2 =	3 - 2 =
2 - 1 =	0 - 0 =

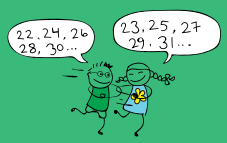

9 - 9 =	9 - 7 =
9 - 5 =	9 - 3 =
9 - 2 =	8 - 6 =
8 - 4 =	8 - 2 =
7 - 5 =	7 - 3 =

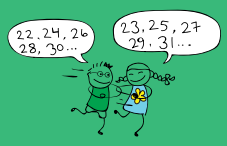

7 - 1 =	6 - 5 =
6 - 3 =	6 - 2 =
5 - 3 =	5 - 1 =
4 - 3 =	4 - 1 =
3 - 1 =	1 - 0 =

Minusstykker - niveau 2.

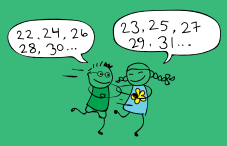

51 - 20 =	70 - 30 =
57 - 35 =	73 - 28 =
44 - 16 =	32 - 29 =
12 - 12 =	34 - 8 =
37 - 12 =	55 - 40 =

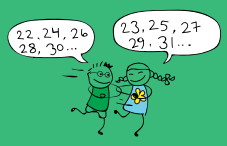

55 - 26 =	59 - 38 =
42 - 7 =	30 - 2 =
12 - 4 =	33 - 18 =
35 - 3 =	17 - 13 =
41 - 18 =	57 - 11 =

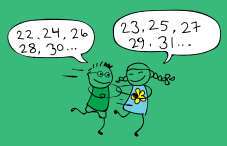

77 - 48 =	29 - 12 =
34 - 32 =	81 - 41 =
83 - 44 =	53 - 23 =
39 - 9 =	43 - 21 =
76 - 40 =	78 - 35 =

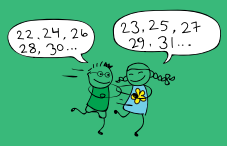

32 - 23 =	17 - 1 =
69 - 36 =	39 - 33 =
95 - 41 =	59 - 54 =
100 - 59 =	62 - 51 =
87 - 36 =	73 - 52 =

Gangestykker - niveau 1

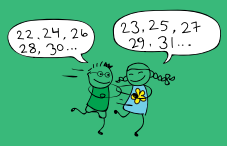

$1 \cdot 5 =$	$1 \cdot 7 =$
$1 \cdot 9 =$	$2 \cdot 4 =$
$2 \cdot 6 =$	$2 \cdot 8 =$
$3 \cdot 3 =$	$3 \cdot 5 =$
$3 \cdot 7 =$	$3 \cdot 9 =$

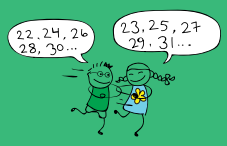

$4 \cdot 5 =$	$4 \cdot 7 =$
$4 \cdot 9 =$	$5 \cdot 6 =$
$5 \cdot 8 =$	$6 \cdot 6 =$
$6 \cdot 8 =$	$7 \cdot 8 =$
$8 \cdot 8 =$	$9 \cdot 9 =$

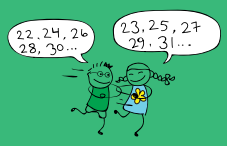

$1 \cdot 6 =$	$1 \cdot 8 =$
$2 \cdot 3 =$	$2 \cdot 5 =$
$2 \cdot 7 =$	$2 \cdot 9 =$
$3 \cdot 4 =$	$3 \cdot 6 =$
$3 \cdot 8 =$	$4 \cdot 4 =$

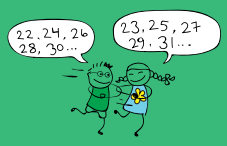

$4 \cdot 6 =$	$4 \cdot 8 =$
$5 \cdot 5 =$	$5 \cdot 7 =$
$5 \cdot 9 =$	$6 \cdot 7 =$
$6 \cdot 9 =$	$7 \cdot 7 =$
$7 \cdot 9 =$	$8 \cdot 9 =$

Gangestykker - niveau 2.

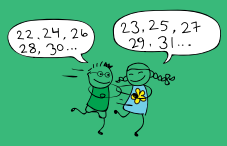

$2 \cdot 10 =$	$4 \cdot 10 =$
$7 \cdot 10 =$	$9 \cdot 10 =$
$2 \cdot 21 =$	$2 \cdot 44 =$
$2 \cdot 60 =$	$3 \cdot 11 =$
$3 \cdot 33 =$	$3 \cdot 52 =$

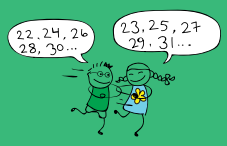

$4 \cdot 30 =$	$4 \cdot 50 =$
$3 \cdot 40 =$	$5 \cdot 31 =$
$5 \cdot 52 =$	$6 \cdot 15 =$
$6 \cdot 30 =$	$7 \cdot 11 =$
$8 \cdot 12 =$	$9 \cdot 15 =$

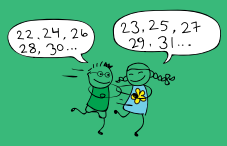

$30 \cdot 10 =$	$3 \cdot 10 =$
$5 \cdot 10 =$	$6 \cdot 10 =$
$8 \cdot 10 =$	$10 \cdot 10 =$
$2 \cdot 32 =$	$2 \cdot 56 =$
$3 \cdot 22 =$	$4 \cdot 22 =$

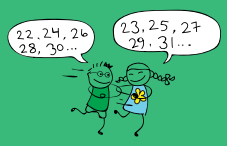

$4 \cdot 41 =$	$5 \cdot 20 =$
$5 \cdot 40 =$	$6 \cdot 12 =$
$6 \cdot 20 =$	$6 \cdot 31 =$
$7 \cdot 20 =$	$8 \cdot 20 =$
$20 \cdot 20 =$	$10 \cdot 100 =$

Divisionsstykker - niveau 1.

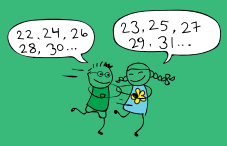

10 : 1 =	10 : 5 =
8 : 2 =	8 : 1 =
7 : 7 =	6 : 2 =
6 : 1 =	4 : 2 =
4 : 1 =	3 : 3 =

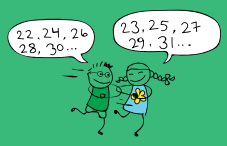

2 : 1 =	20 : 10 =
20 : 4 =	18 : 6 =
16 : 8 =	16 : 2 =
15 : 5 =	12 : 3 =
10 : 2 =	10 : 10 =

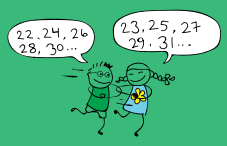

9 : 3 =	8 : 8 =
8 : 4 =	7 : 1 =
6 : 3 =	4 : 4 =
3 : 1 =	20 : 5 =
20 : 2 =	18 : 9 =

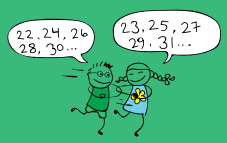

17 : 1 =	16 : 4 =
15 : 3 =	14 : 2 =
13 : 13 =	12 : 6 =
12 : 2 =	9 : 9 =

Divisionsstykker - niveau 2.

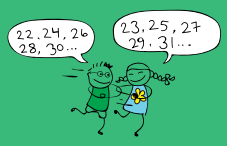

45 : 15 =	46 : 23 =
65 : 5 =	56 : 28 =
96 : 12 =	36 : 36 =
66 : 33 =	90 : 10 =
90 : 9 =	48 : 48 =

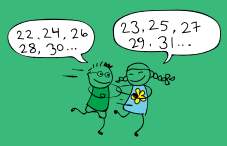

48 : 12 =	68 : 4 =
76 : 19 =	84 : 12 =
82 : 41 =	48 : 48 =
80 : 16 =	74 : 37 =
49 : 7 =	87 : 29 =

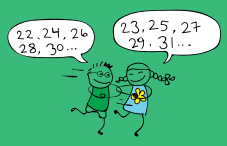

78 : 13 =	94 : 1 =
35 : 35 =	72 : 24 =
69 : 23 =	56 : 14 =
84 : 14 =	54 : 6 =
60 : 20 =	52 : 26 =

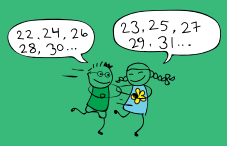

42 : 42 =	49 : 49 =
68 : 17 =	39 : 39 =
90 : 10 =	44 : 22 =
0 : 66 =	29 : 29 =
90 : 6 =	40 : 40 =

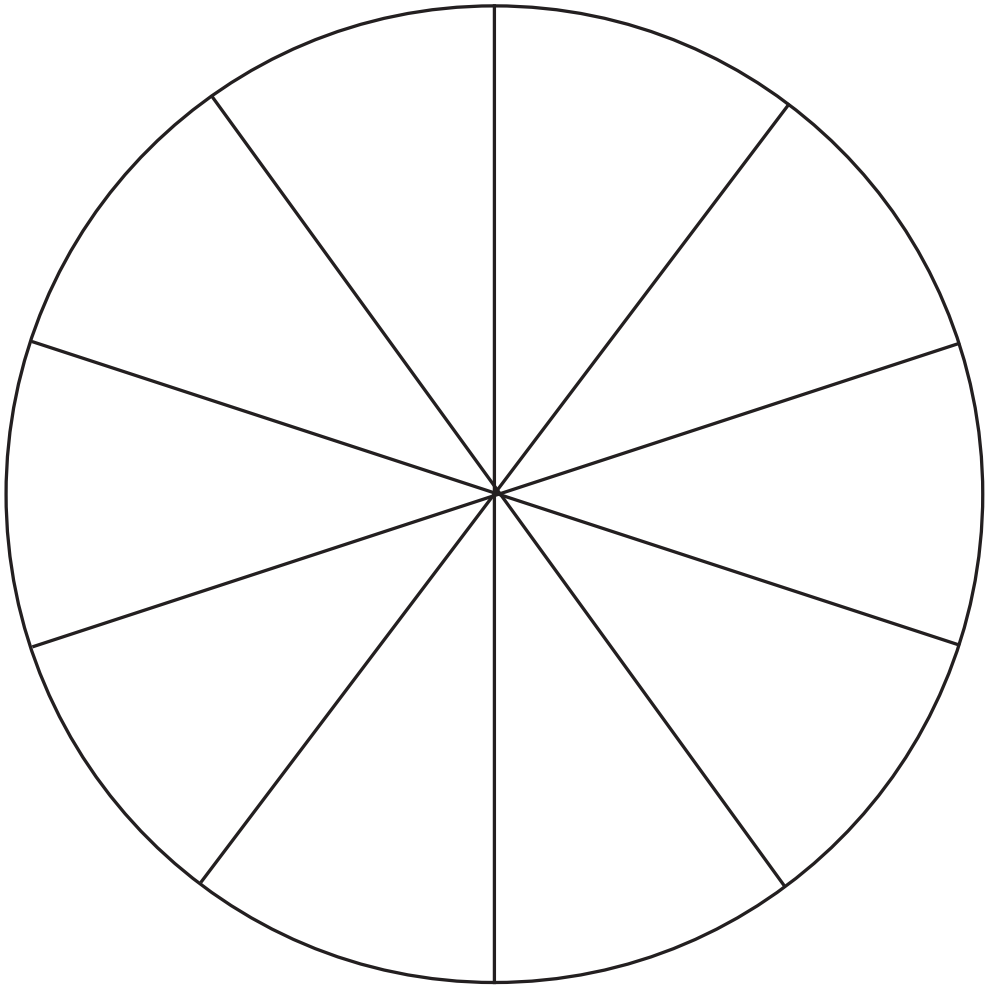

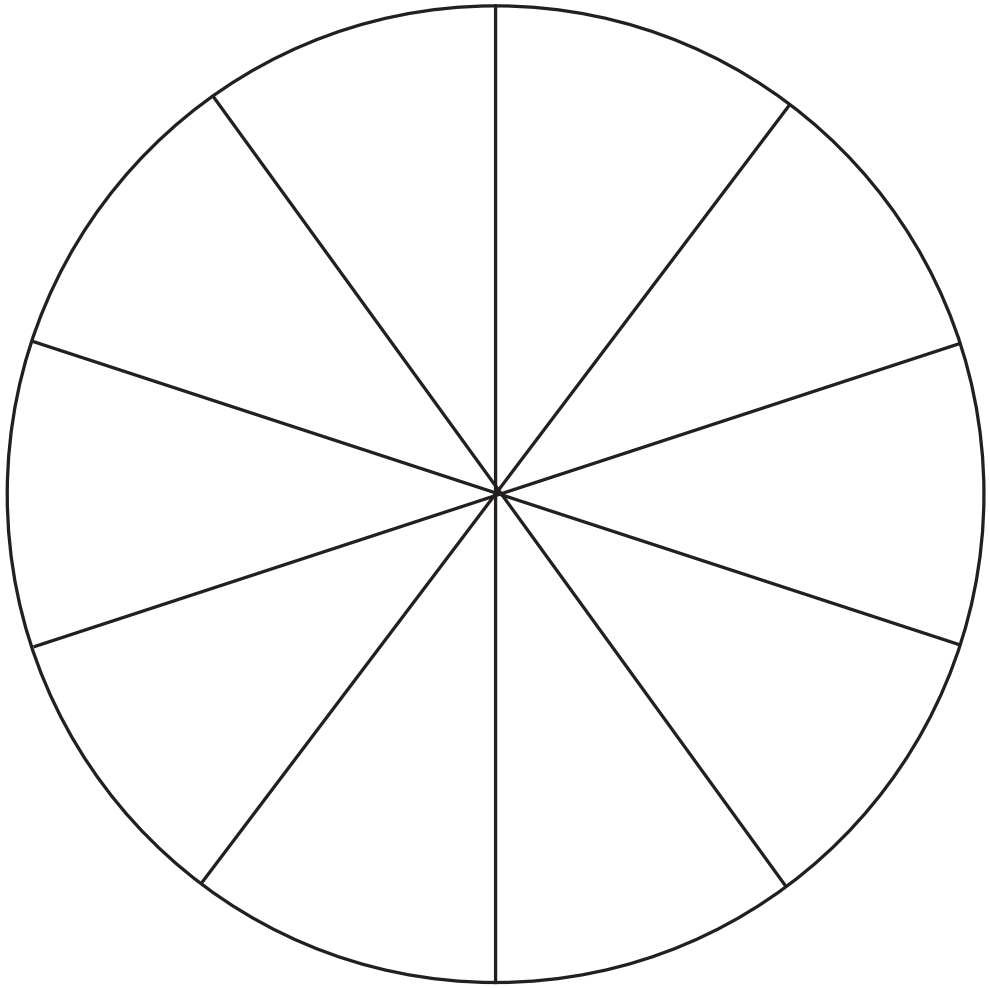

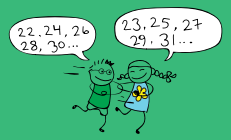
22, 24, 26
28, 30...
23, 25, 27
29, 31...

Cykelhjulet

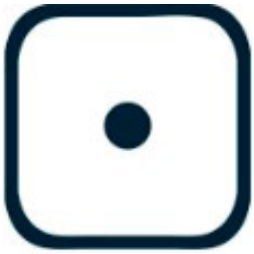	**Ryk 1 kegle frem og** **løs en opgave**
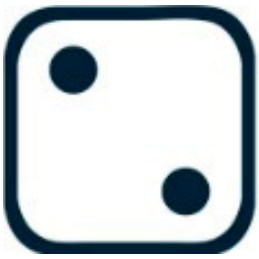	**Lav 2 sprællemænd** 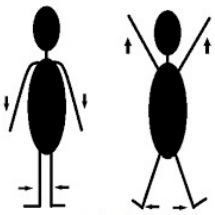
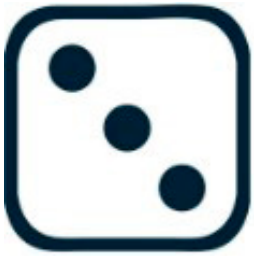	**Ryk 3 kegler TILBAGE og** **løs en opgave**
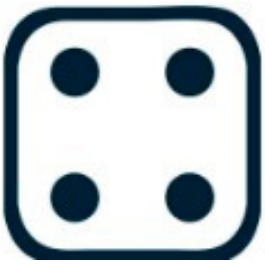	**Lav 4 ”high fives” med hænder og fødder** 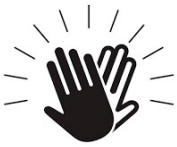
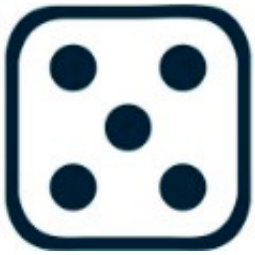	**Ryk 5 kegler frem og** **løs en opgave**
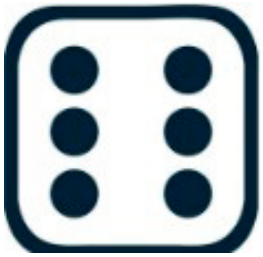	**Tabt tur** 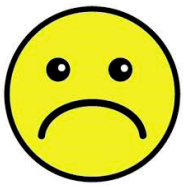

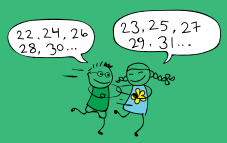

Cykelhjulet

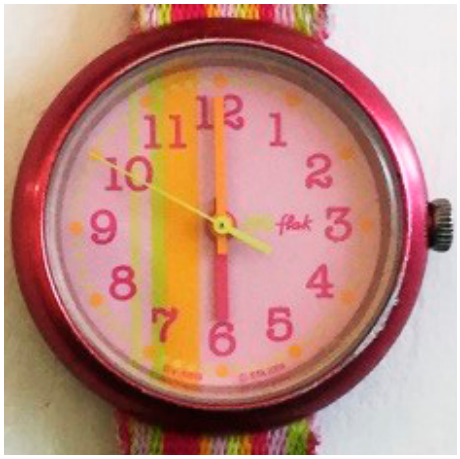

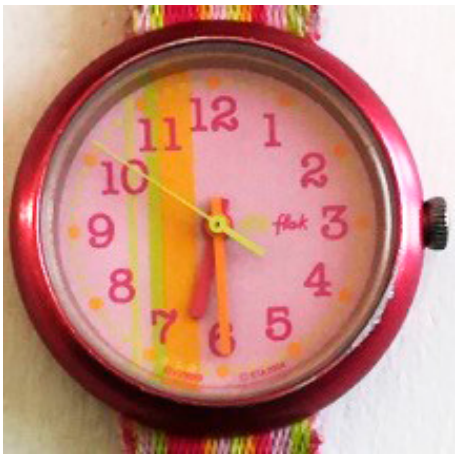

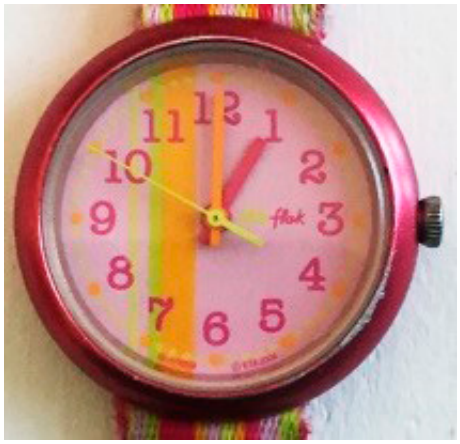

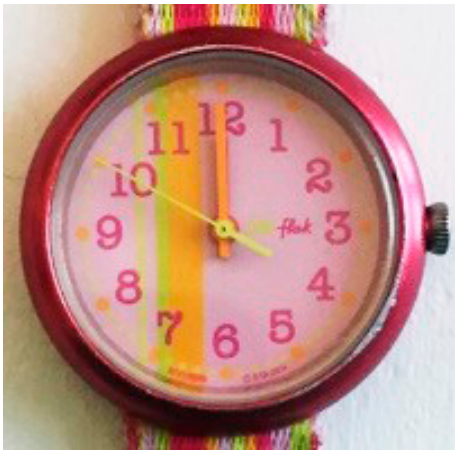

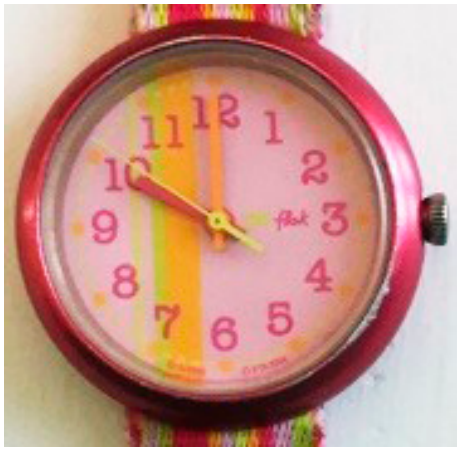

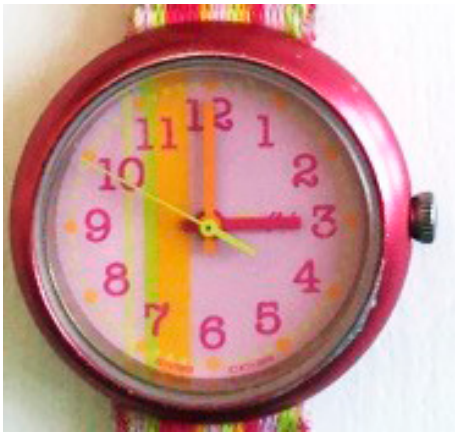

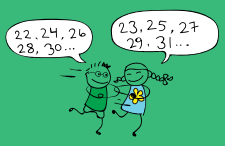

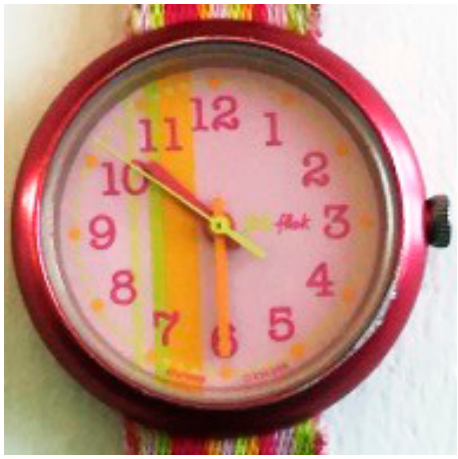

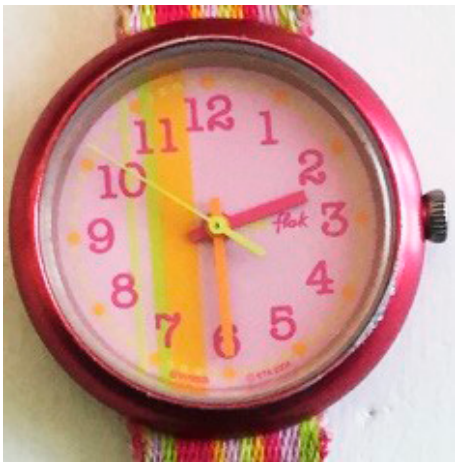

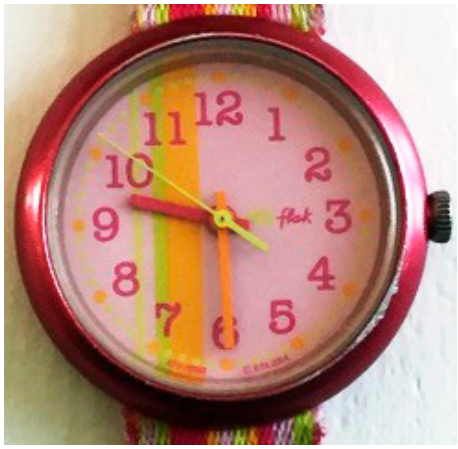

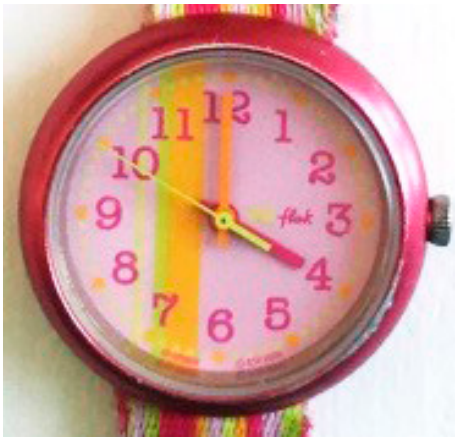

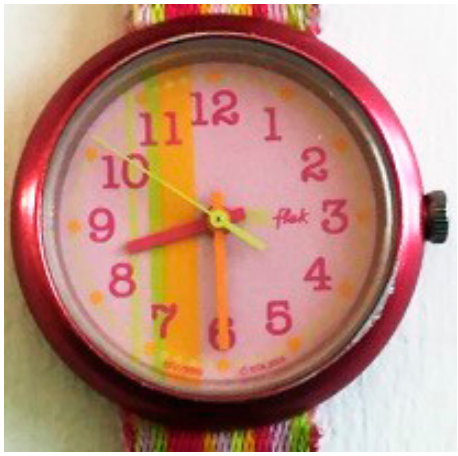

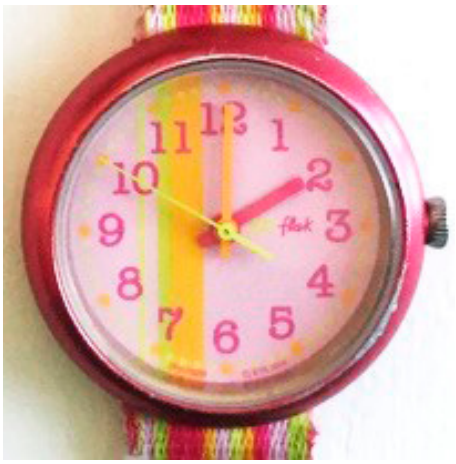

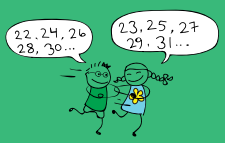

At aflæse klokken, timer og minutter på en urskive

22, 24, 26
28, 30...
23, 25, 27
29, 31...

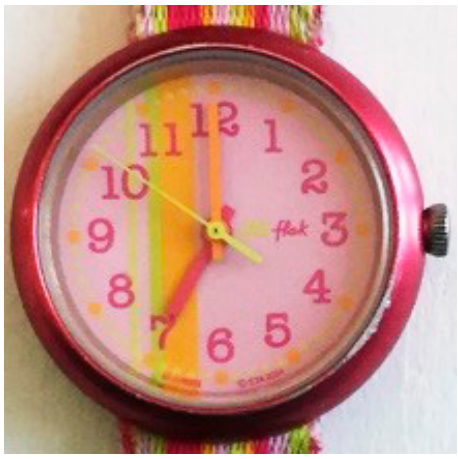

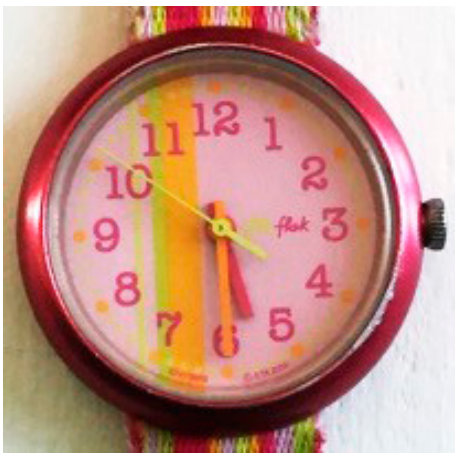

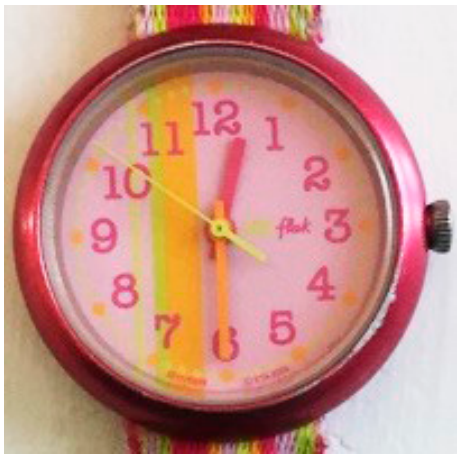

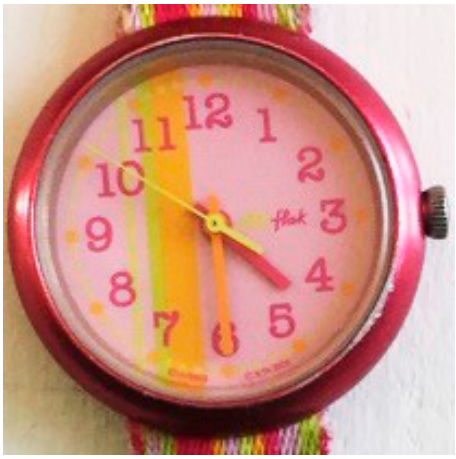

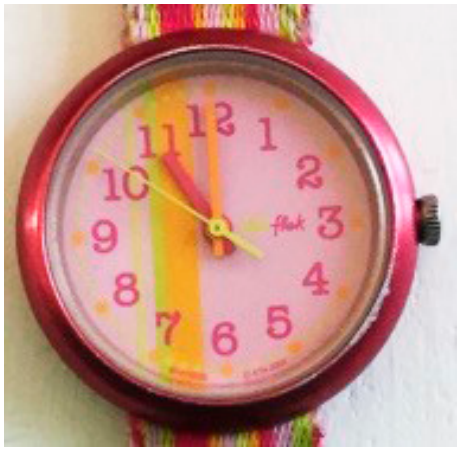

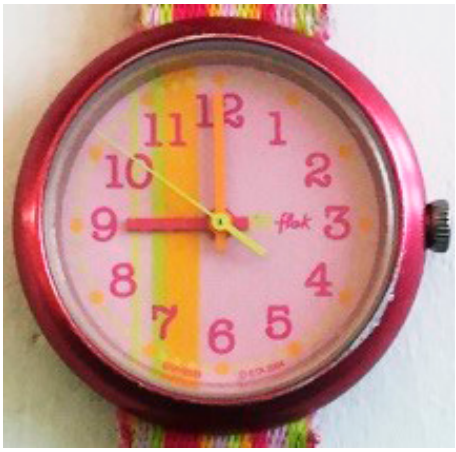

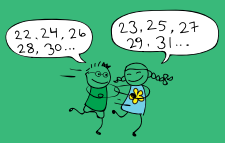
22, 24, 26
28, 30...
23, 25, 27
29, 31...

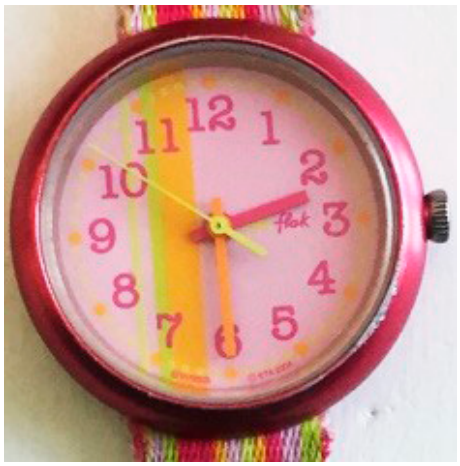

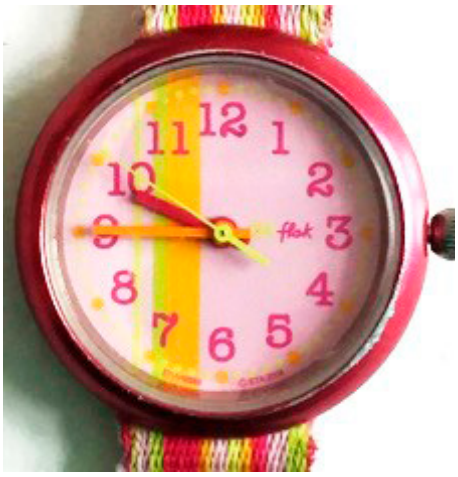

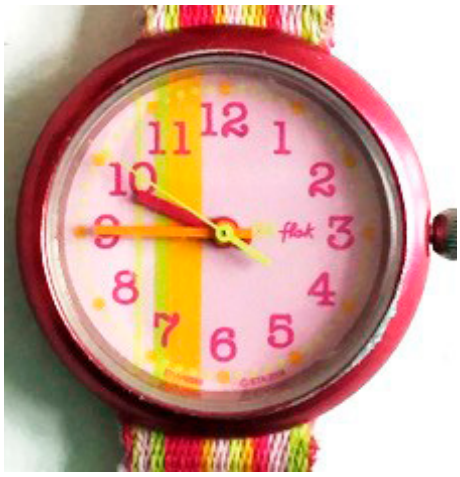

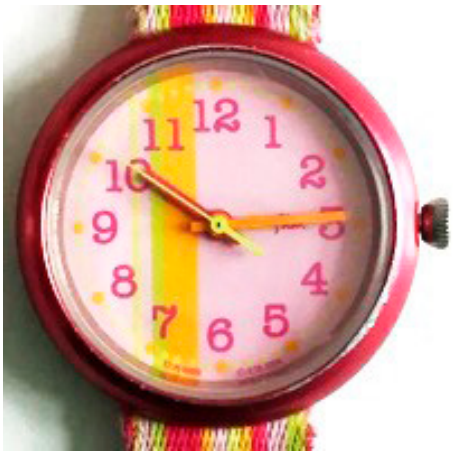

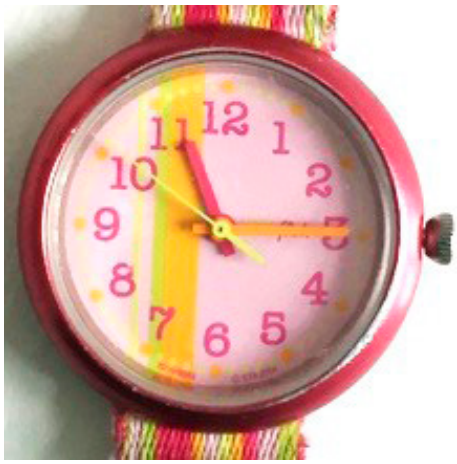

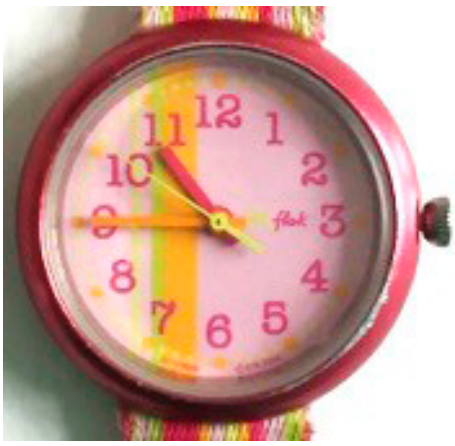

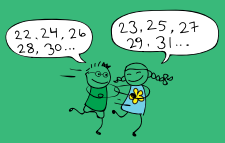
22, 24, 26
28, 30...
23, 25, 27
29, 31...

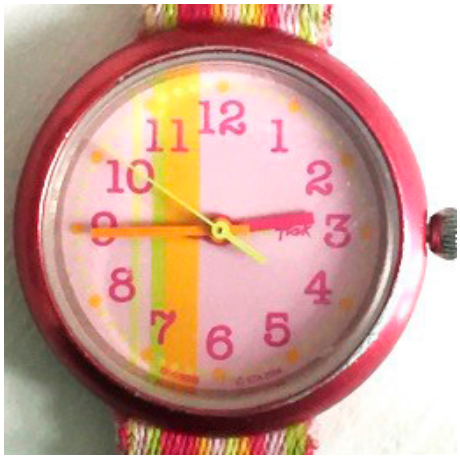

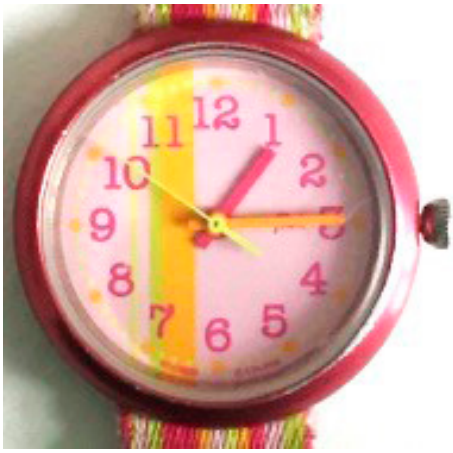

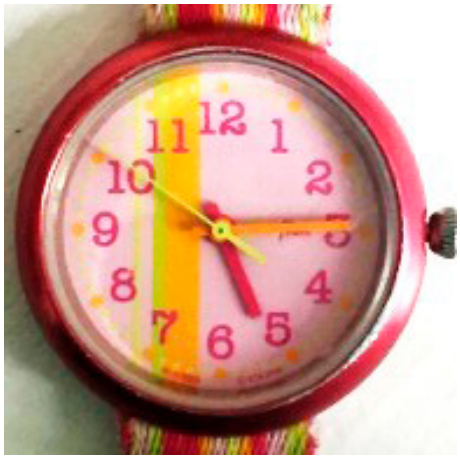

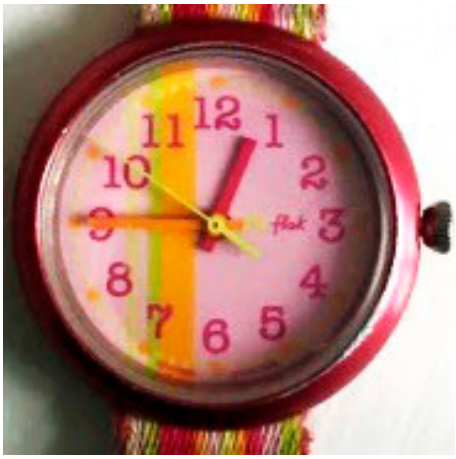

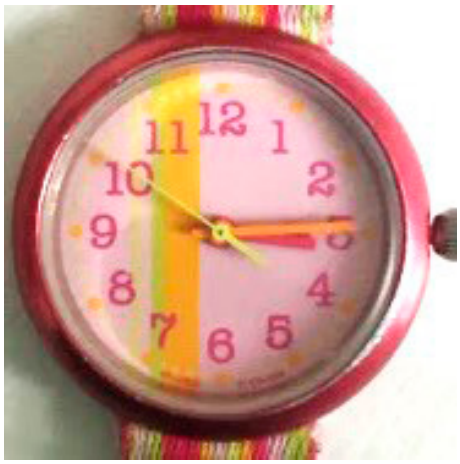

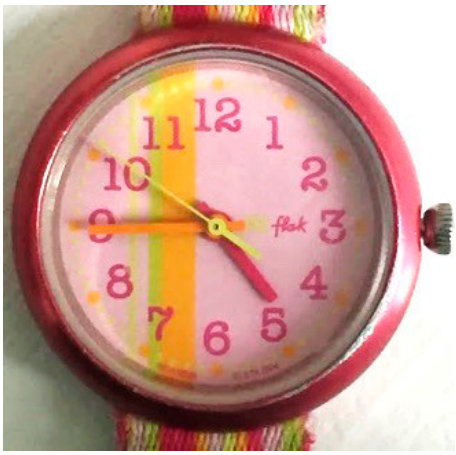

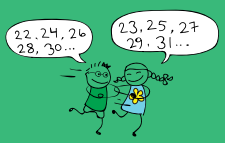
22, 24, 26
28, 30...
23, 25, 27
29, 31...

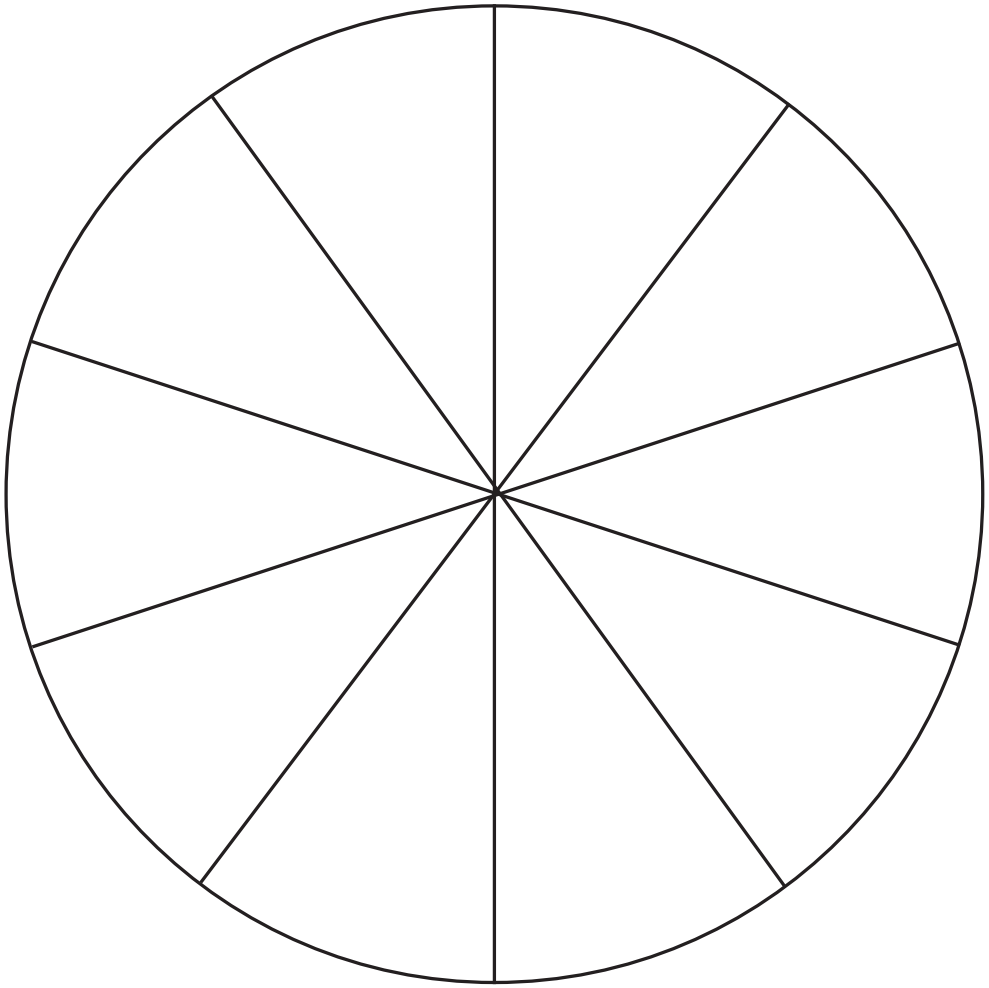

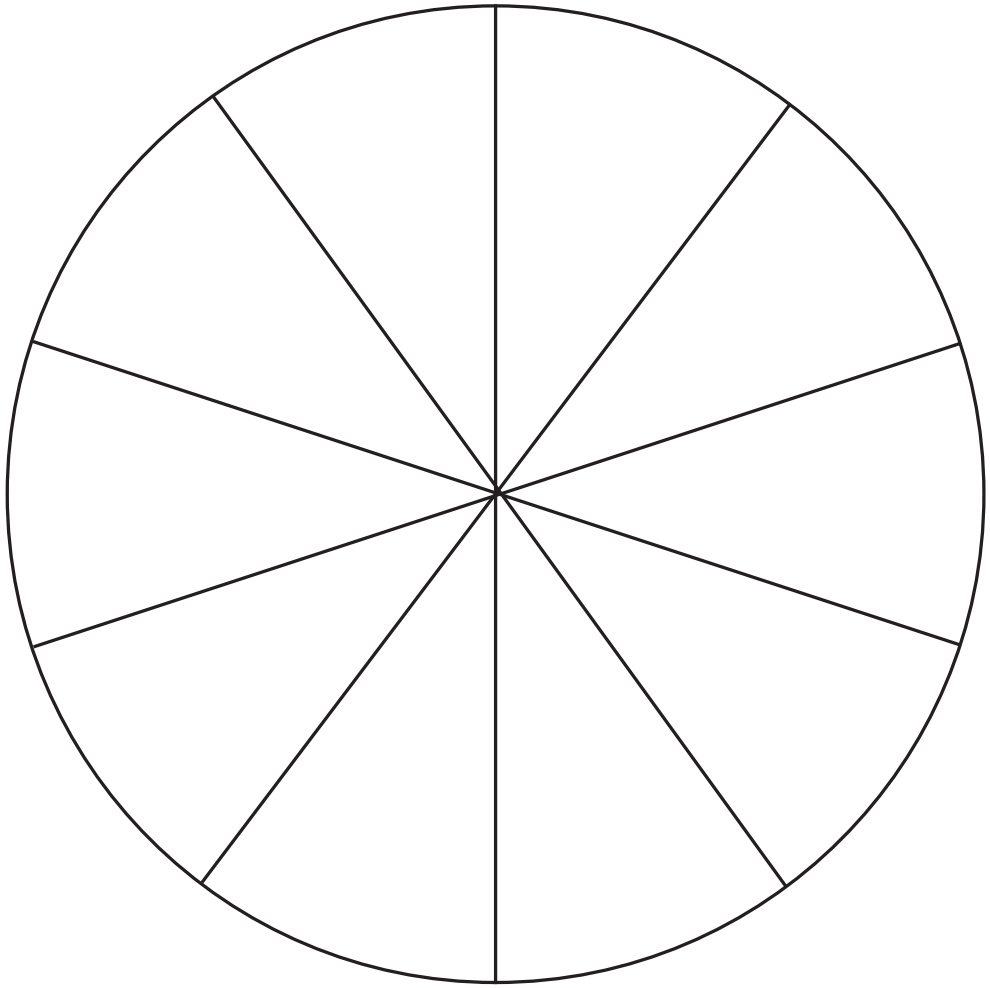

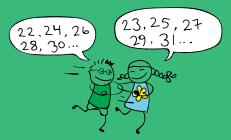
22, 24, 26
28, 30...
23, 25, 27
29, 31...

Cykelhjulet

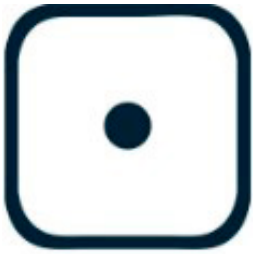	**Ryk 1 kegle frem og** **løs en opgave**
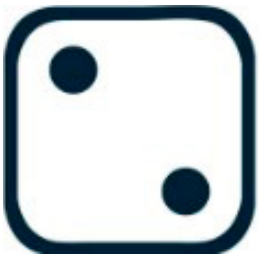	**Lav 2 sprællemænd** 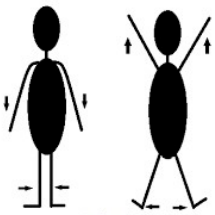
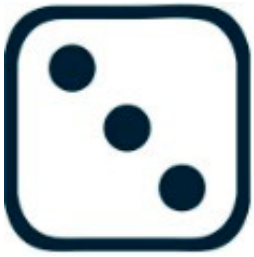	**Ryk 3 kegler TILBAGE og** **løs en opgave**
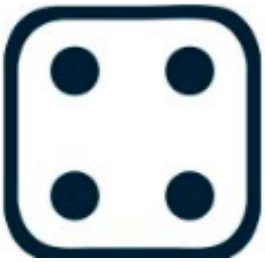	**Lav 4 ”high fives” med hænder og fødder** 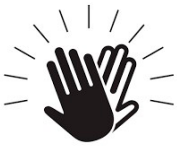
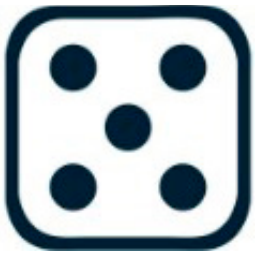	**Ryk 5 kegler frem og** **løs en opgave**
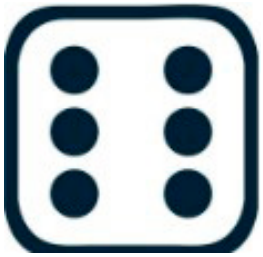	**Tabt tur** 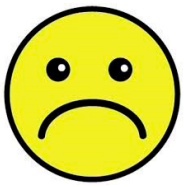

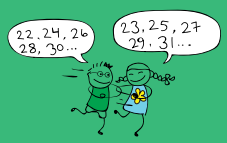

Cykelhjulet

At aflæse negative tal på et termometer

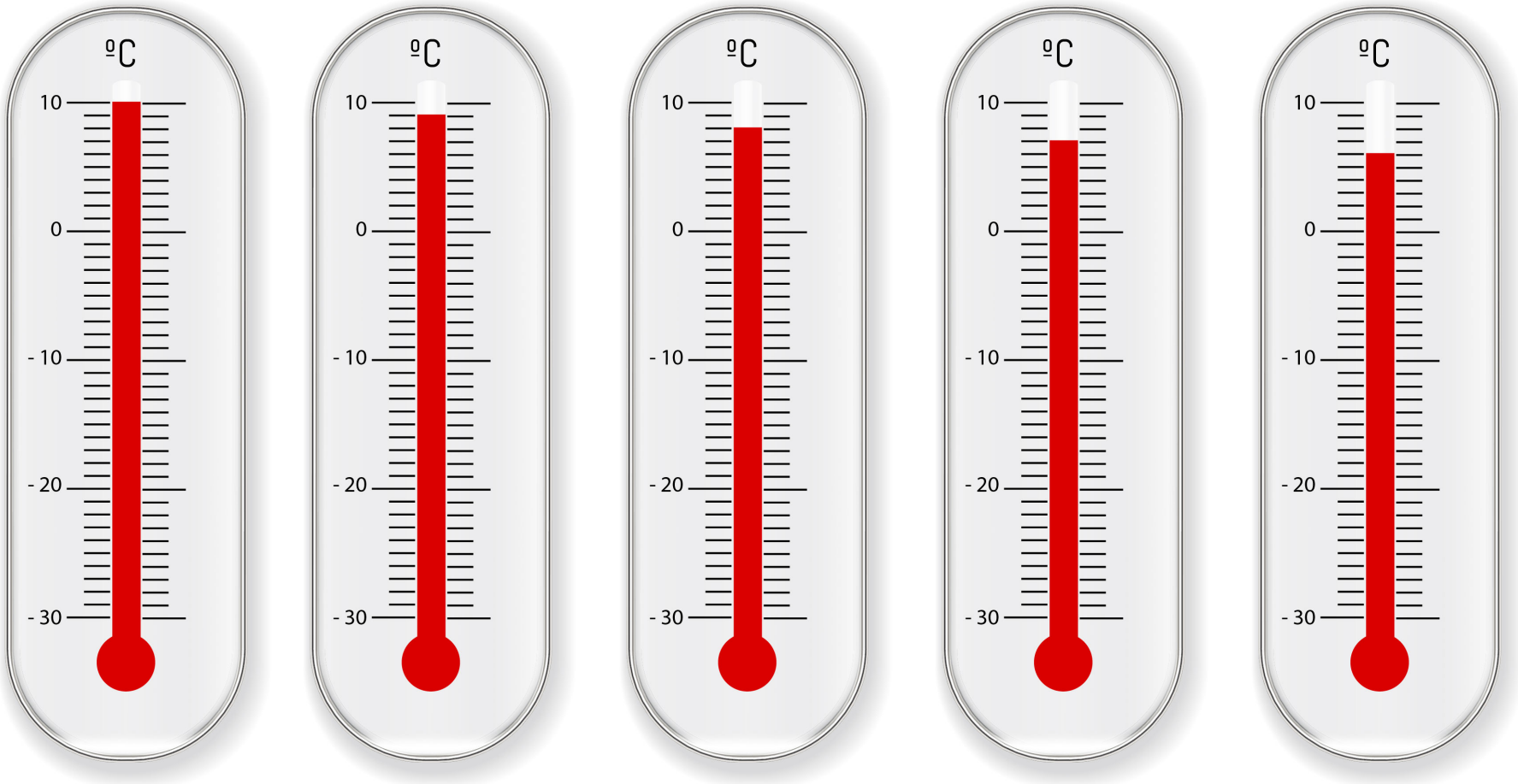

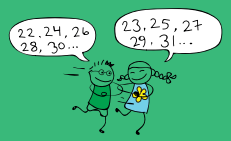

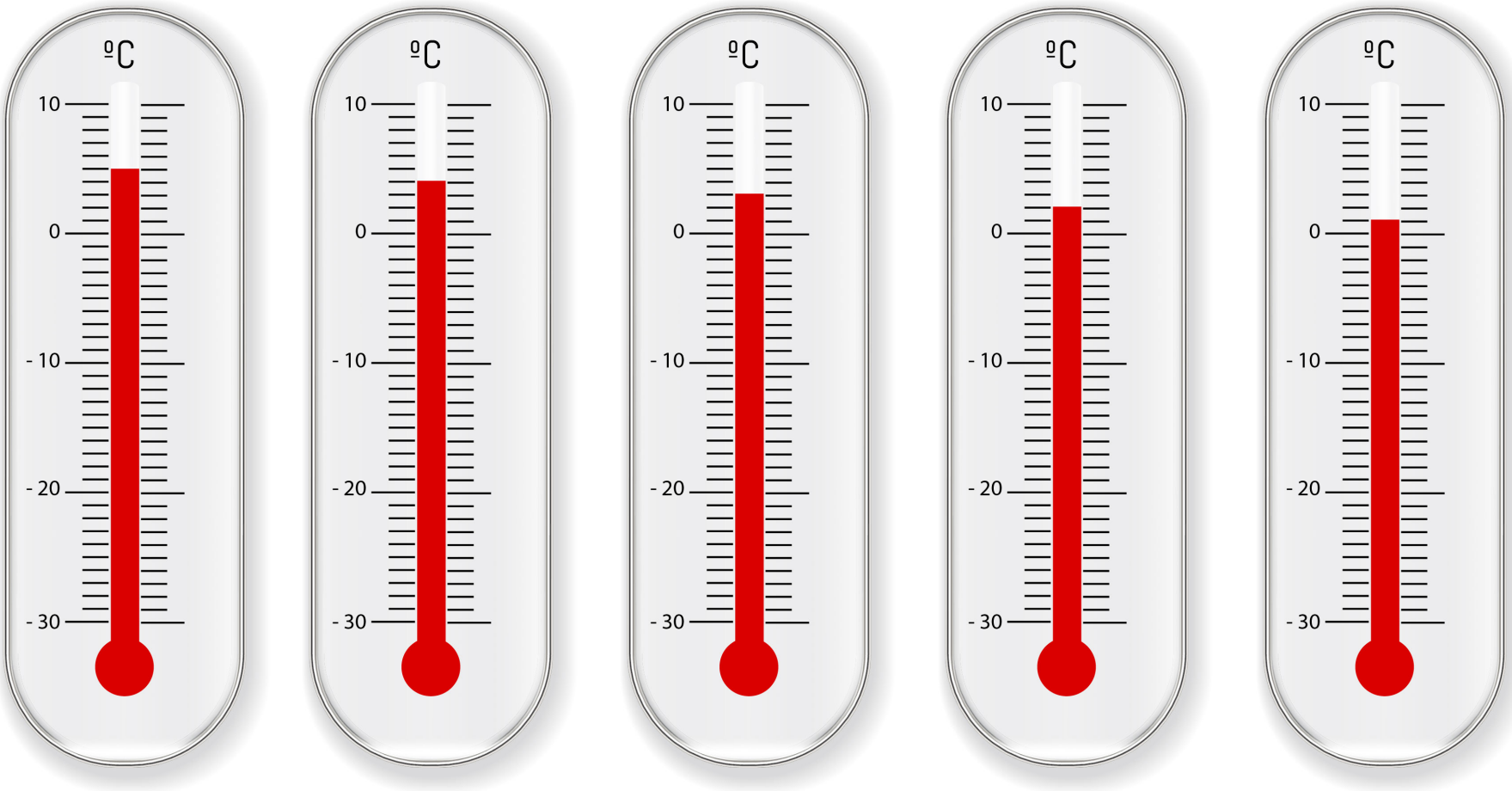

40 termometre.

ºC
10
0
- 10
- 20
- 30
ºC
10
0
- 10
- 20
- 30
ºC
10
0
- 10

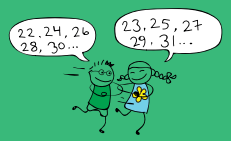

- 20
- 30
ºC
10
0
- 10
- 20
- 30
ºC
10
0
- 10
- 20
- 30

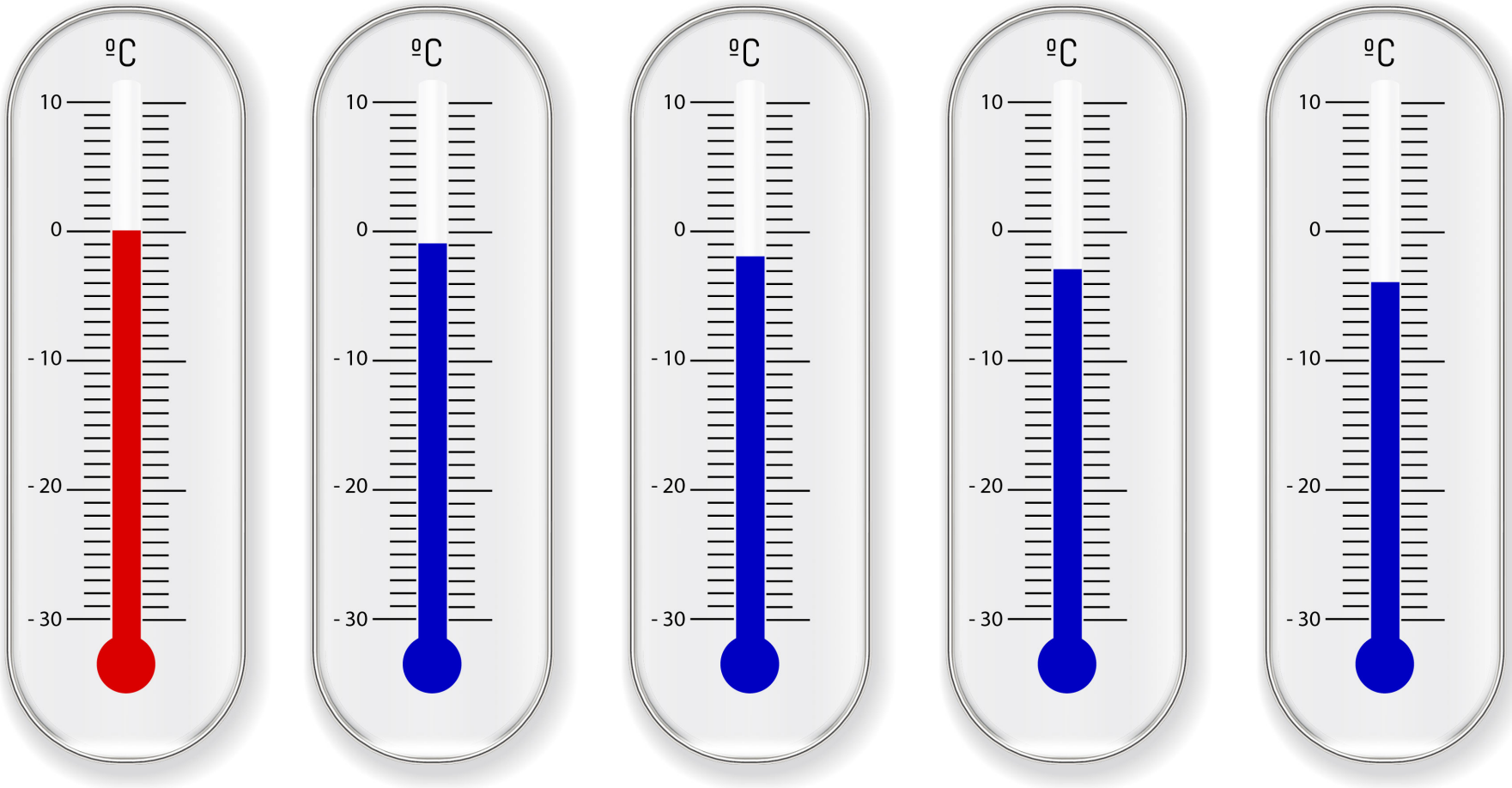

22, 24, 26
28, 30...
23, 25, 27
29, 31...

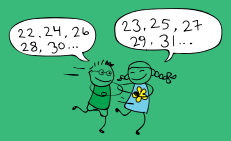

ºC
10
0
- 10
- 20
- 30

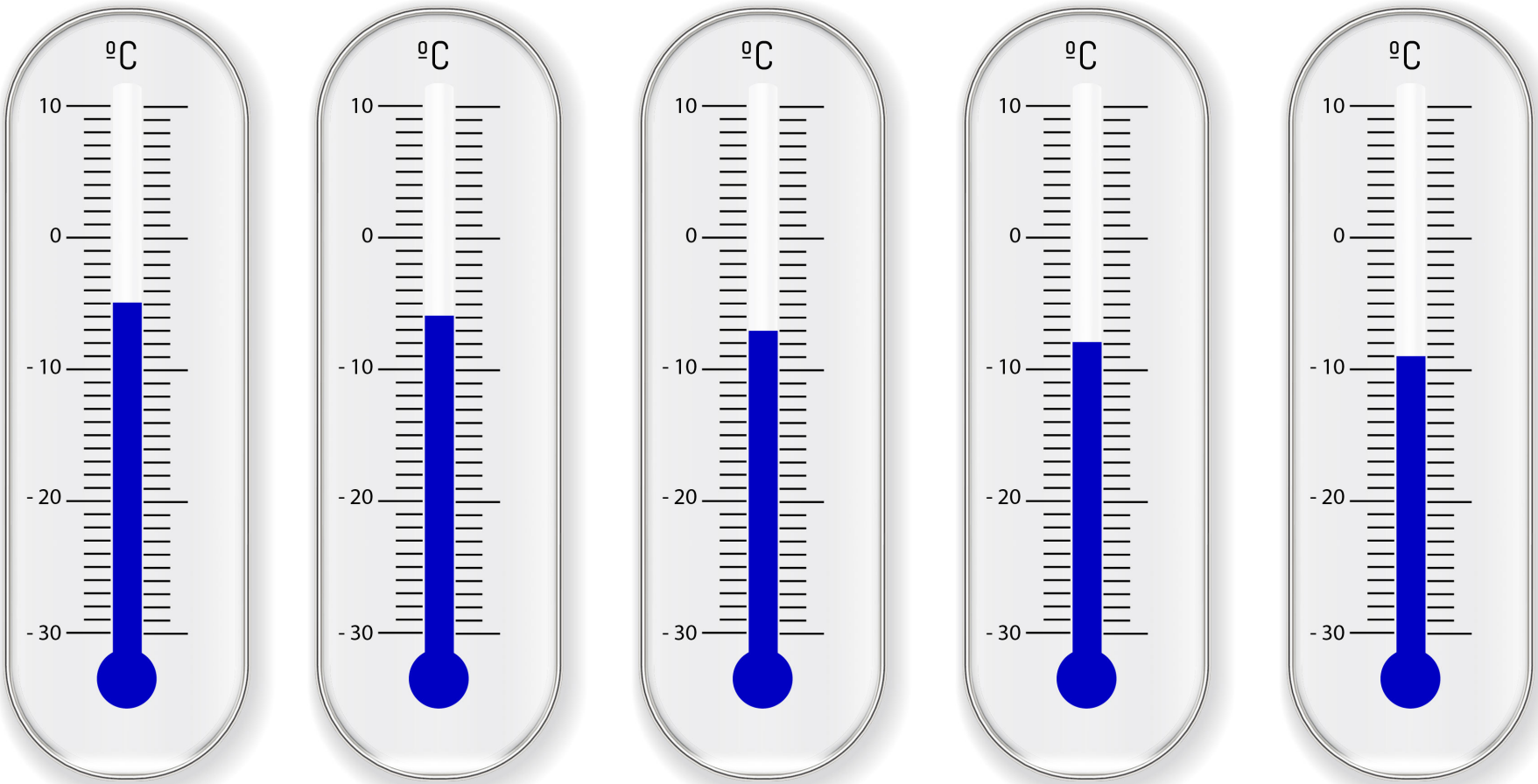

22, 24, 26
28, 30...
23, 25, 27
29, 31...

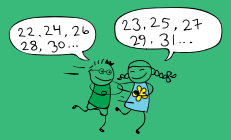

ºC
10
0
- 10
- 20
- 30

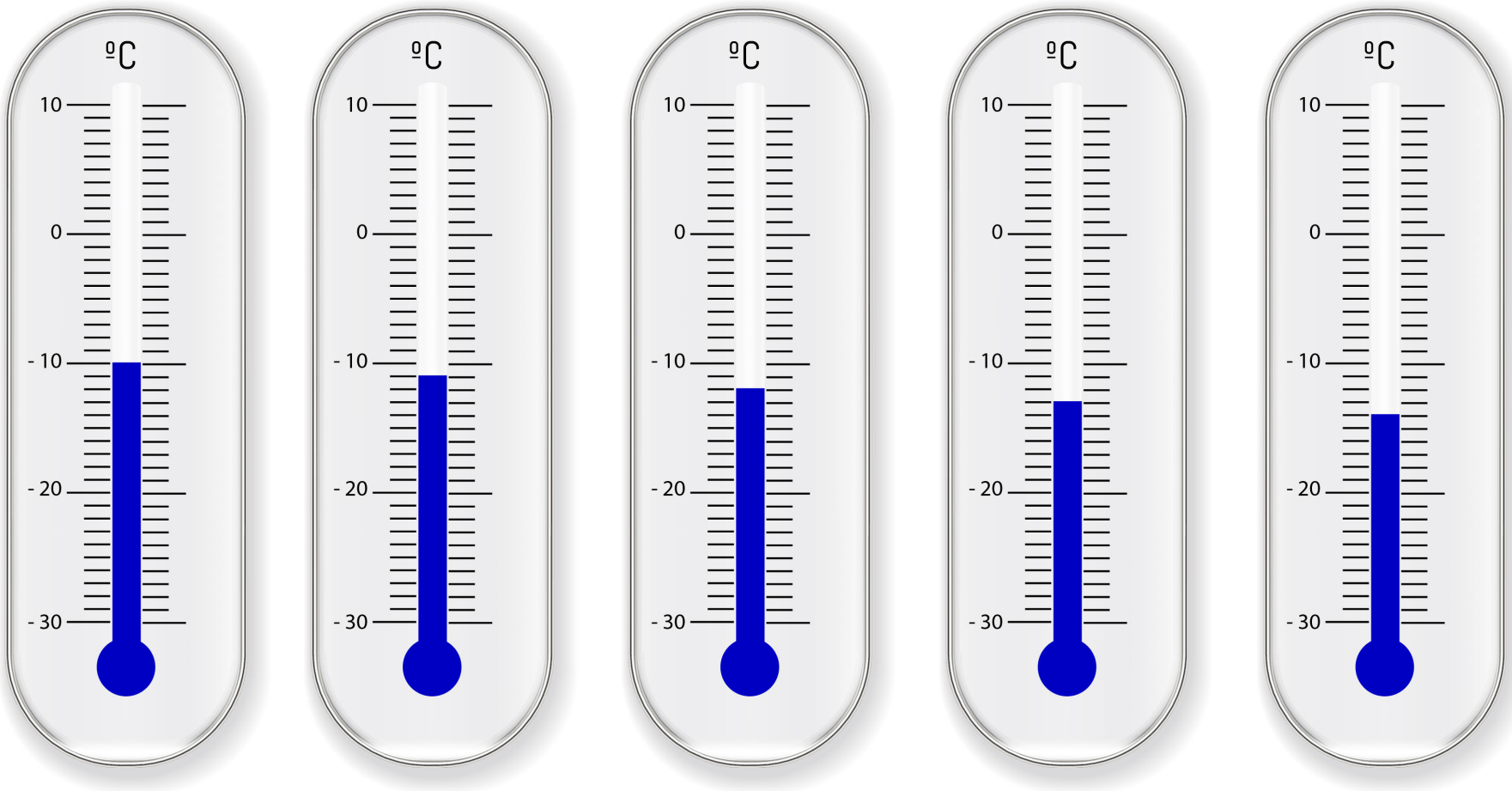

22, 24, 26
28, 30...
23, 25, 27
29, 31...

ºC
10
0
- 10
- 20
- 30
ºC
10
0
- 10
- 20
- 30
ºC
10
0
- 10

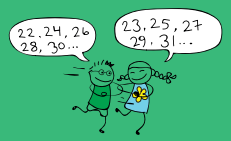

- 20
- 30
ºC
10
0
- 10
- 20
- 30
ºC
10
0
- 10
- 20
- 30

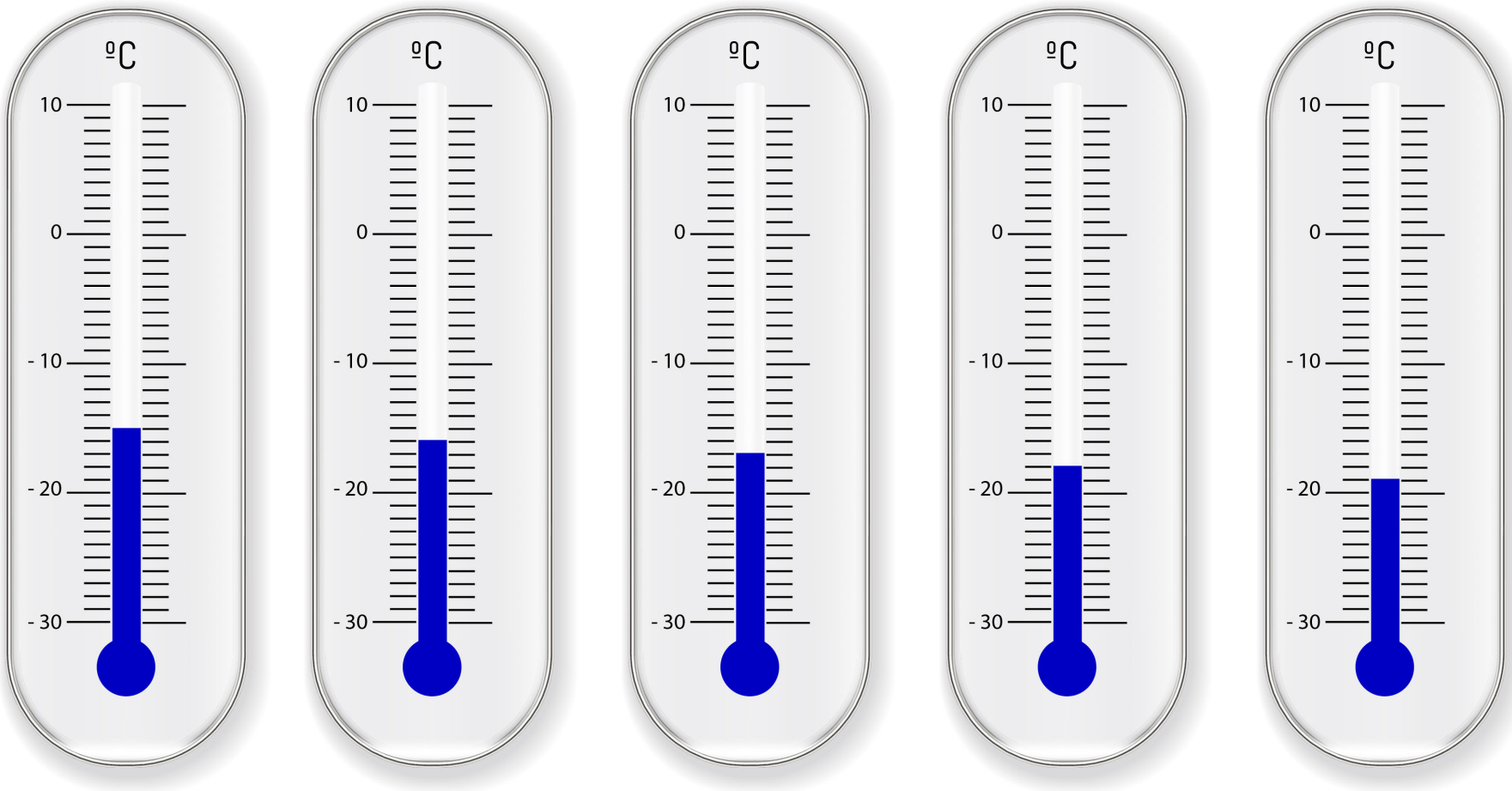

22, 24, 26
28, 30...
23, 25, 27
29, 31...

ºC
10
0
- 10
- 20
- 30
ºC
10
0
- 10
- 20
- 30
ºC
10
0
- 10
- 20
- 30

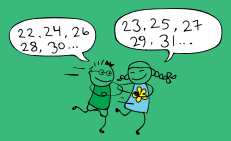

ºC
10
0
- 10
- 20
- 30
ºC
10
0
- 10
- 20
- 30

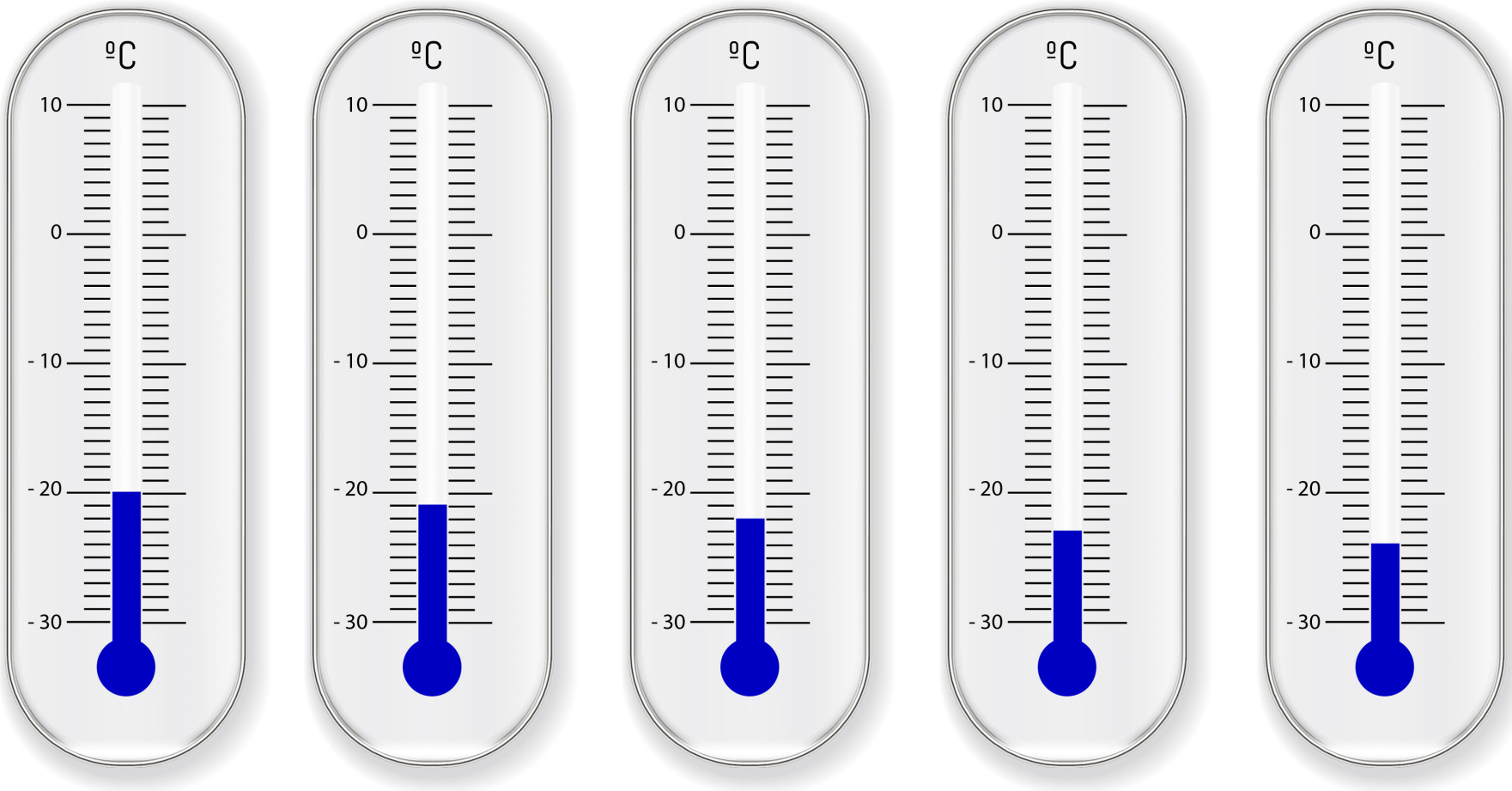

22, 24, 26
28, 30...
23, 25, 27
29, 31...

ºC
10
0
- 10
- 20
- 30
ºC
10
0
- 10
- 20
- 30
ºC
10
0
- 10
- 20
- 30

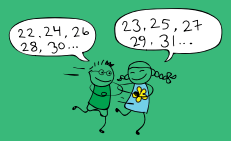

ºC
10
0
- 10
- 20
- 30
ºC
10
0
- 10
- 20
- 30

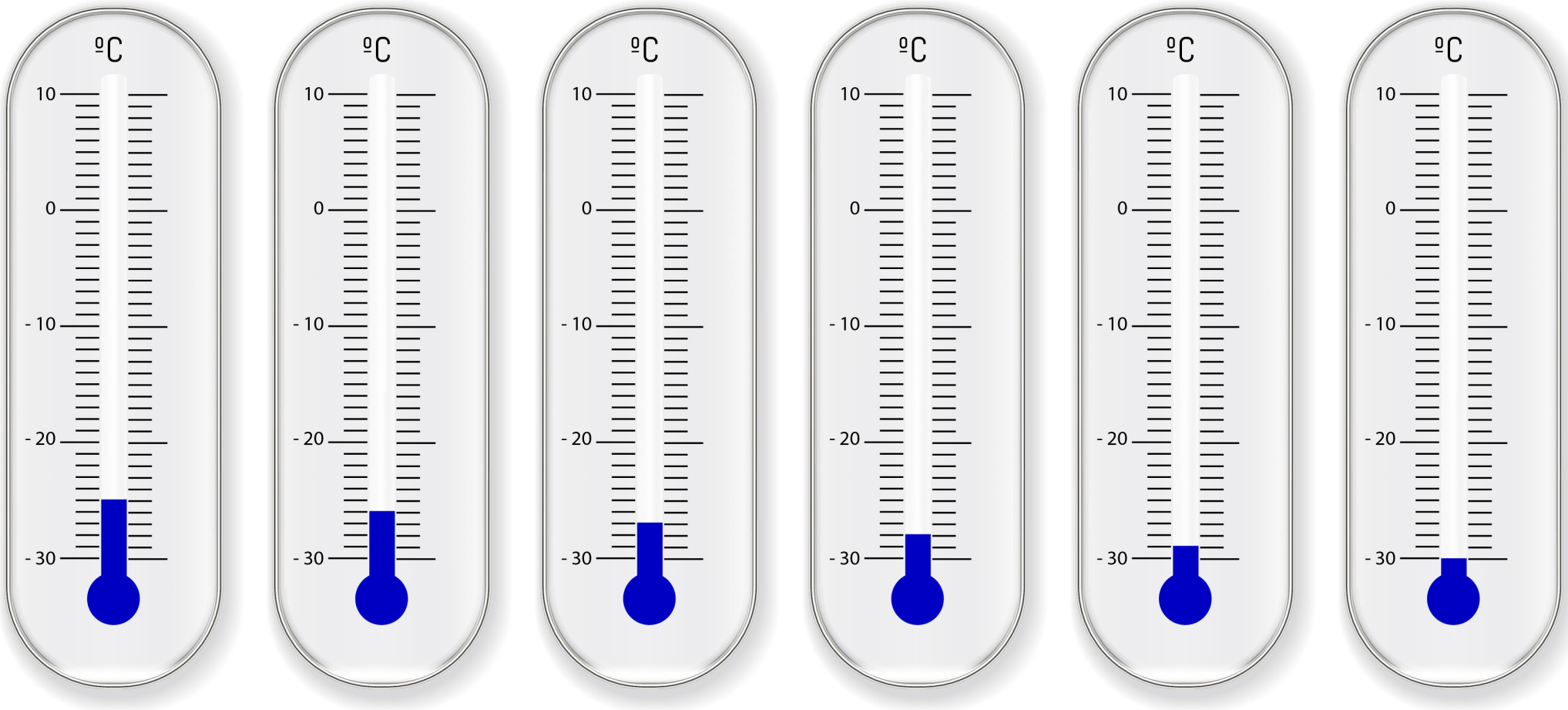

22, 24, 26
28, 30...
23, 25, 27
29, 31...

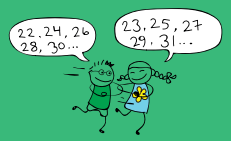

ºC
10
0
- 10
- 20
- 30

22, 24, 26
28, 30...
23, 25, 27
29, 31...

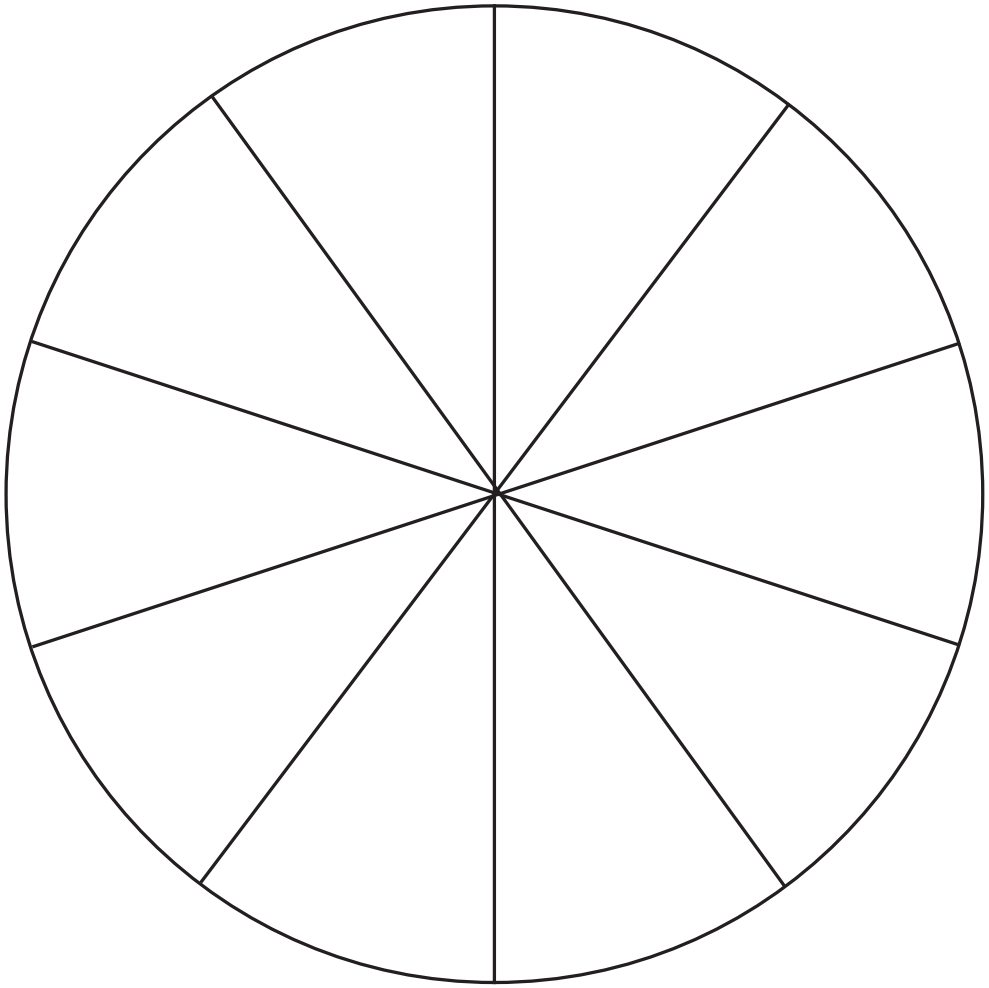

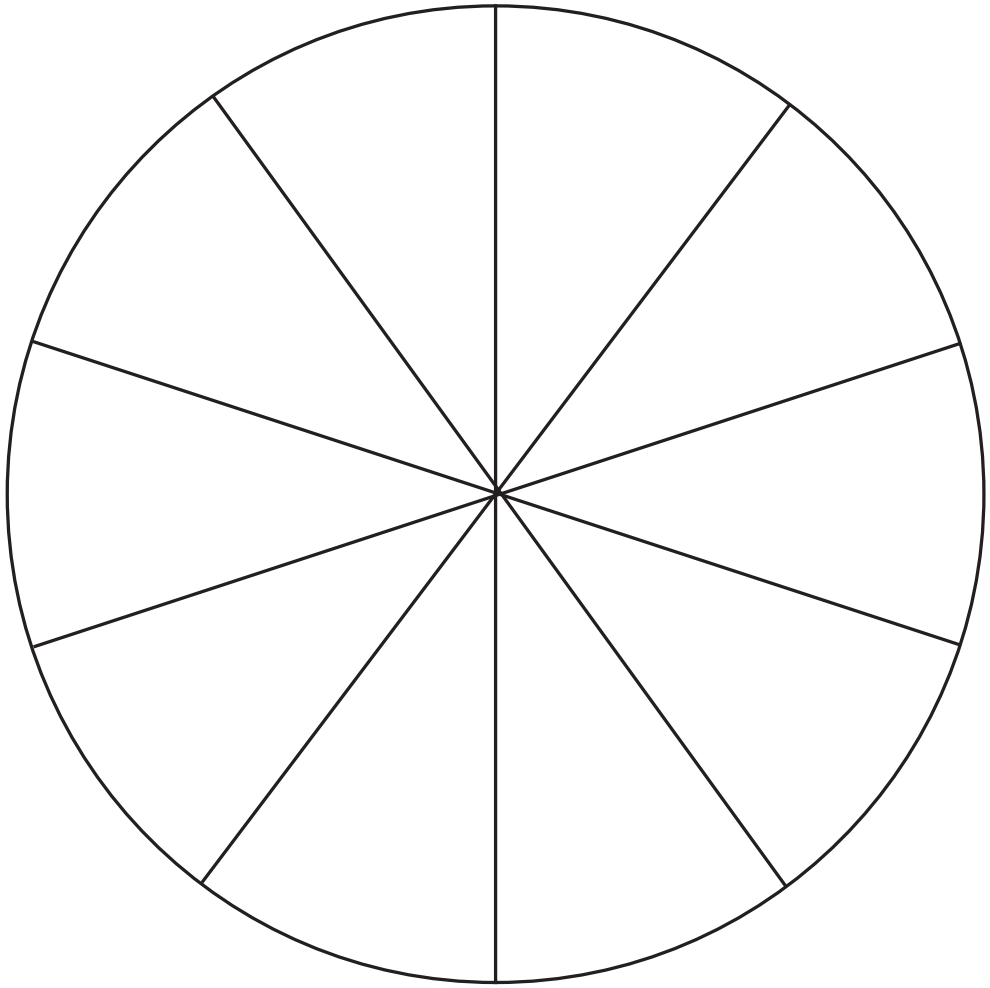

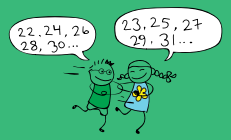
22, 24, 26
28, 30...
23, 25, 27
29, 31...

Cykelhjulet

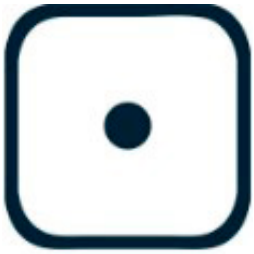	**Ryk 1 kegle frem og** **løs en opgave**
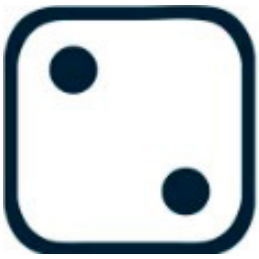	**Lav 2 sprællemænd** 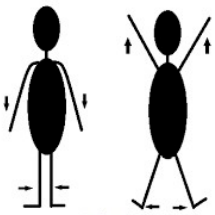
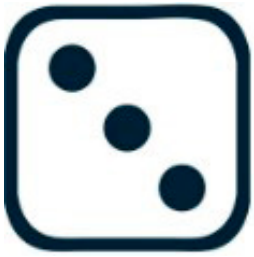	**Ryk 3 kegler TILBAGE og** **løs en opgave**
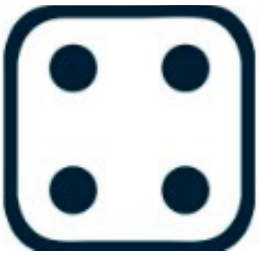	**Lav 4 ”high fives” med hænder og fødder** 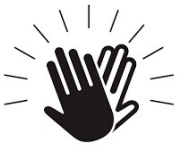
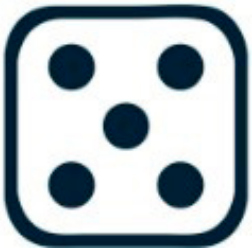	**Ryk 5 kegler frem og** **løs en opgave**
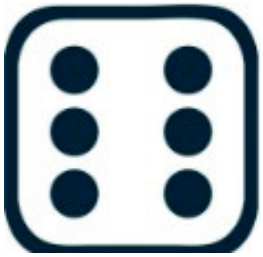	**Tabt tur** 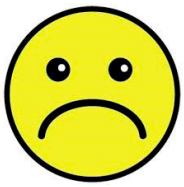

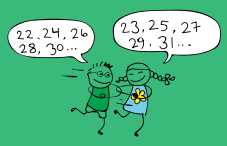

Cykelhjulet

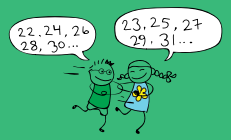

At kende forskel på symbolerne <, > og =

10 < 20	40 < 60	24 < 25
30 < 35	50 < 60	66 < 77
24 < 37	80< 99	90 < 93

10 > 9	81 > 71	2 > 1
33 > 22	47 > 46	100 > 33
45 > 4	37 > 35	40 > 30

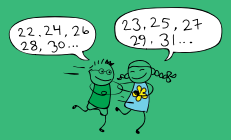

$$55 > 50$$

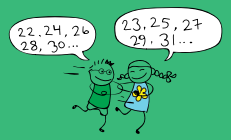

45 + 15 = 90 - 30	10 + 20 = 15 + 15	10 + 20 = 2 · 15
45 - 15 = 3 ·10	50 - 10 = 4 ·10	30 + 20 = 70 - 20
50 + 30 = 8 · 10	40 - 10 = 3 · 10	50 + 20 = 100 - 30

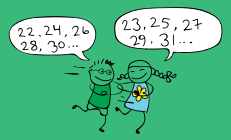

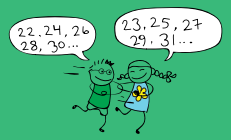

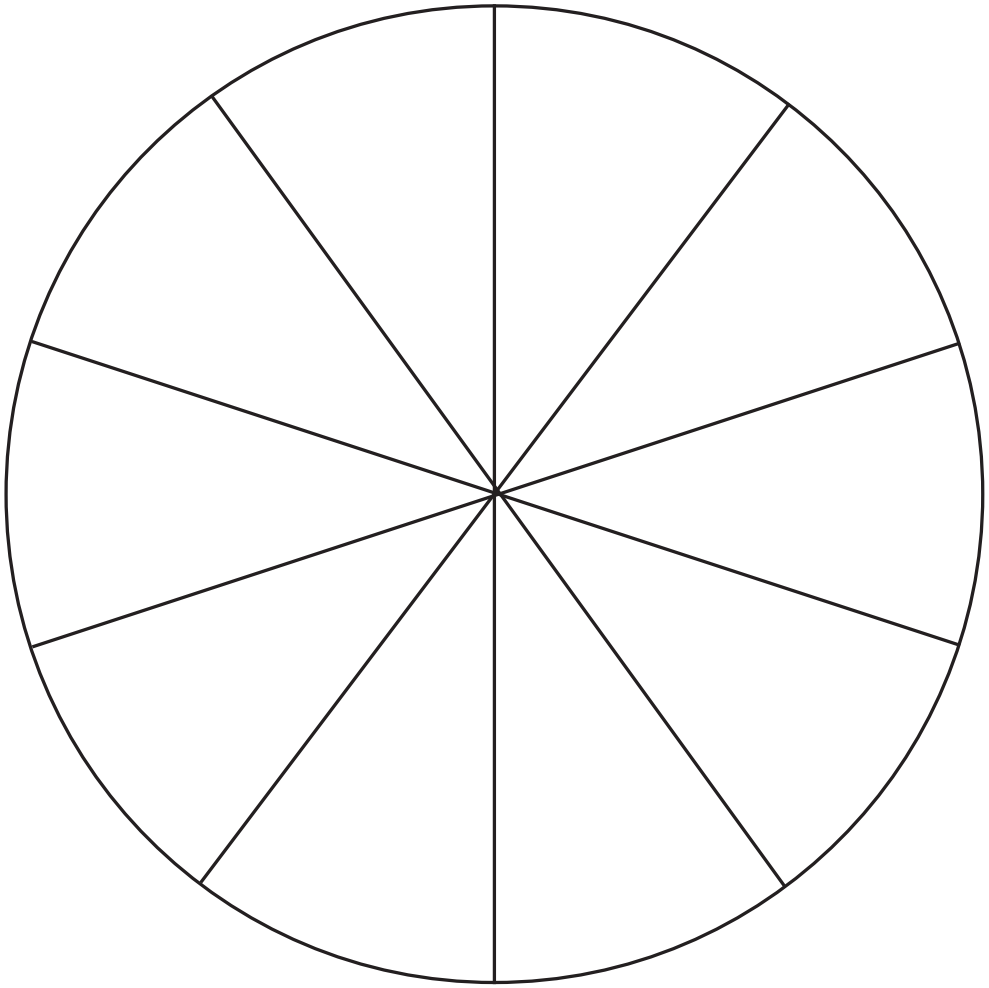

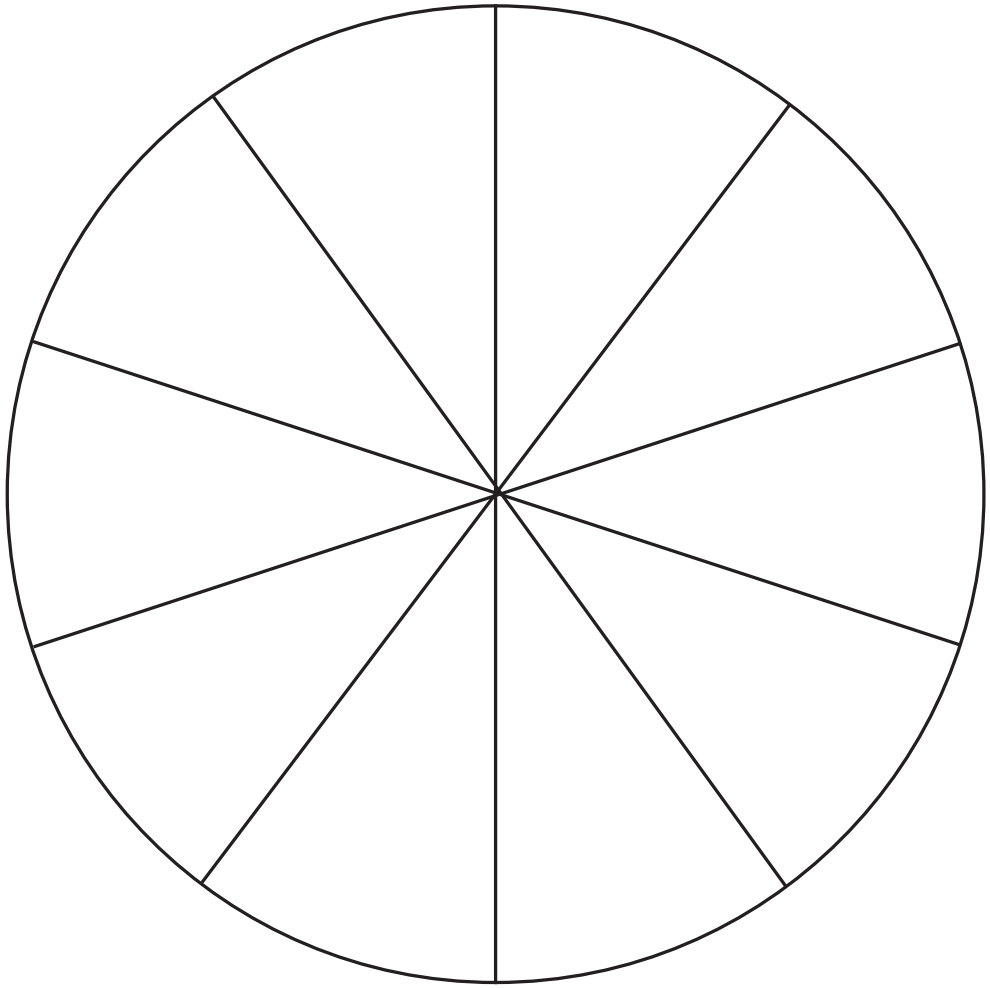

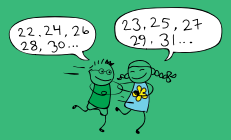

35+15
= 70-20

22, 24, 26
28, 30...
23, 25, 27
29, 31...

Cykelhjulet

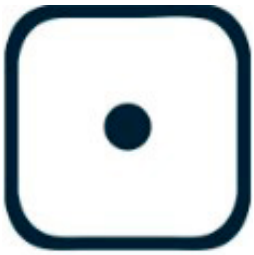	**Ryk 1 kegle frem og** **løs en opgave**
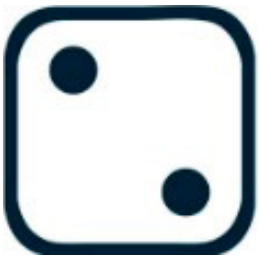	**Lav 2 sprællemænd** 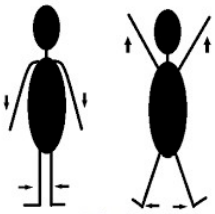
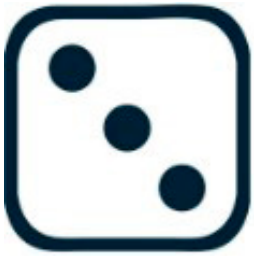	**Ryk 3 kegler TILBAGE og** **løs en opgave**
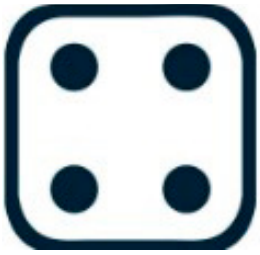	**Lav 4 "high fives" med hænder og fødder** 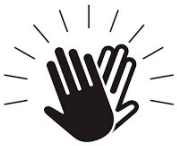
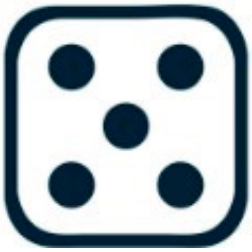	**Ryk 5 kegler frem og** **løs en opgave**
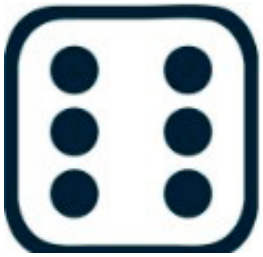	**Tabt tur** 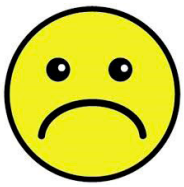

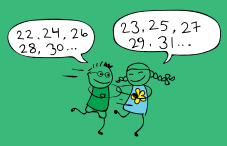

Cykelhjulet

At benævne cifrenes placering i positionssystemet

30 tal.

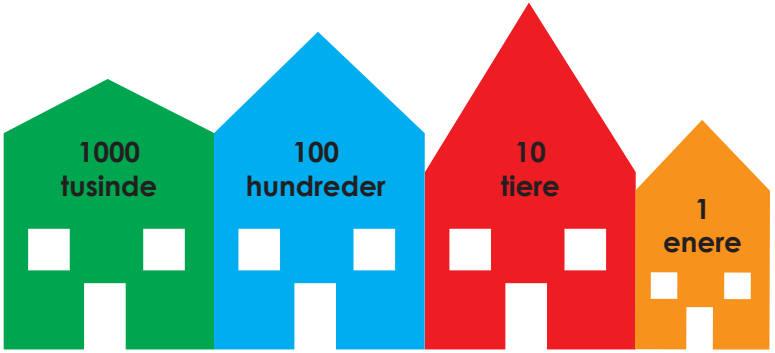

3143

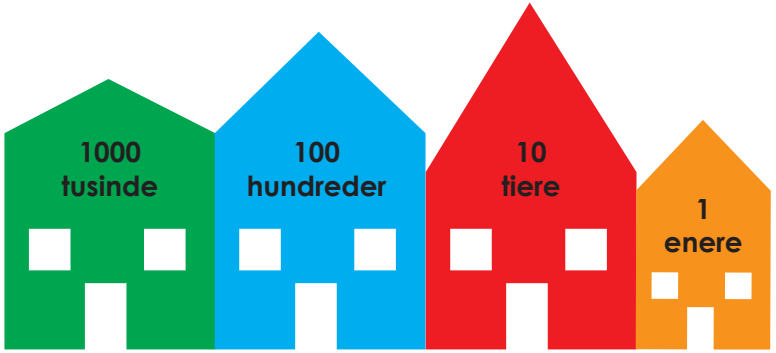

6152

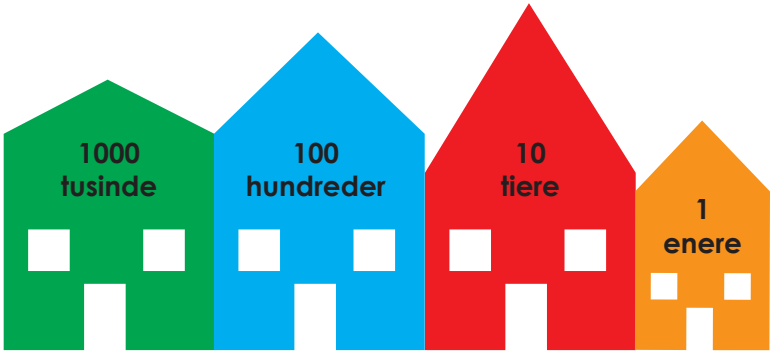

8125

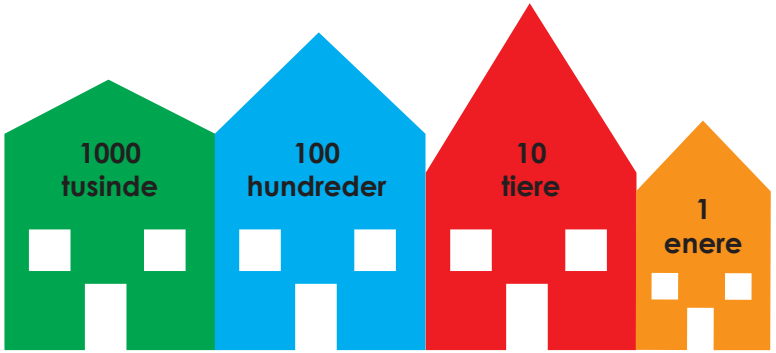

4245

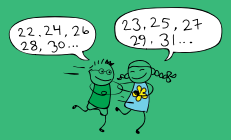

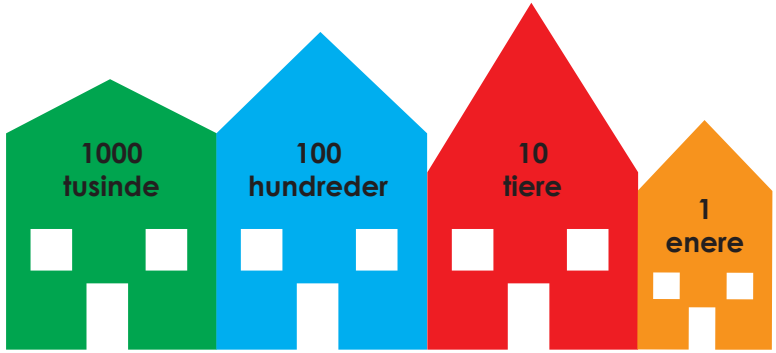

9287

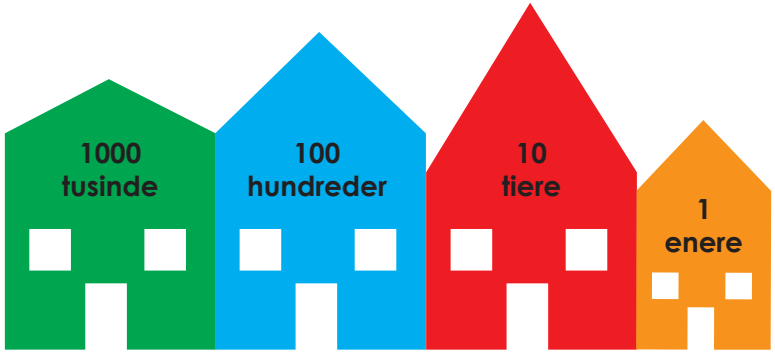

2265

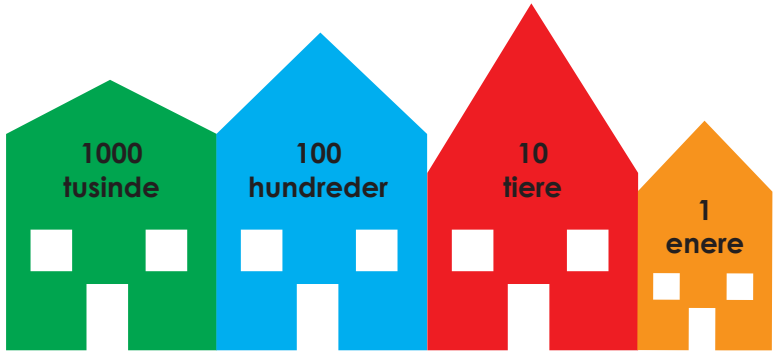

1396

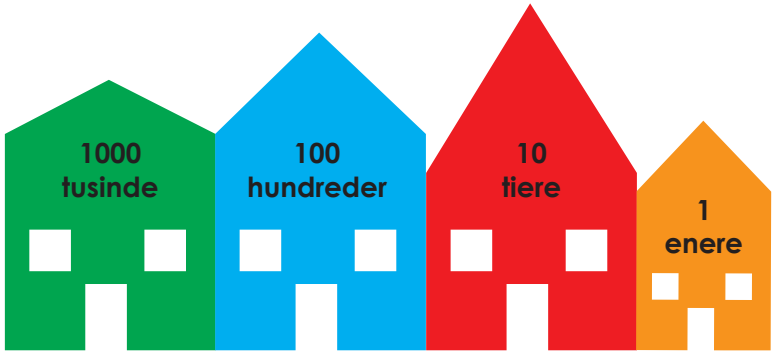

6372

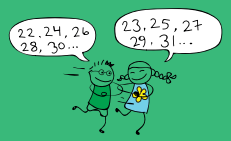

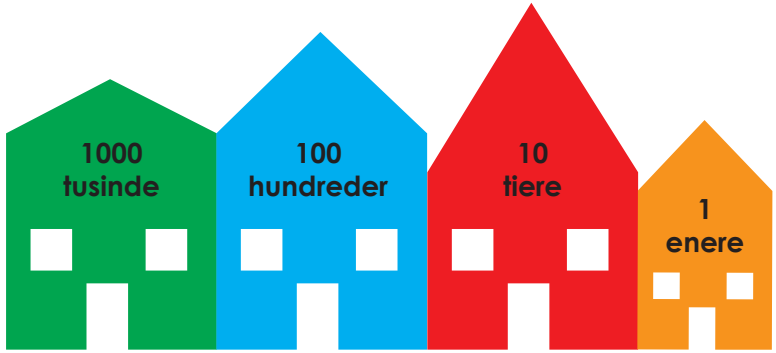

8364

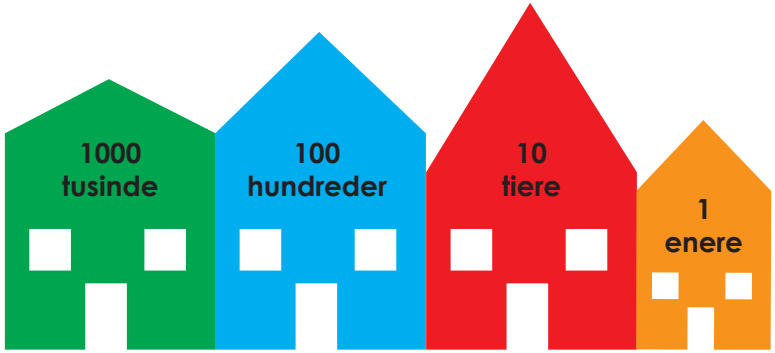

9185

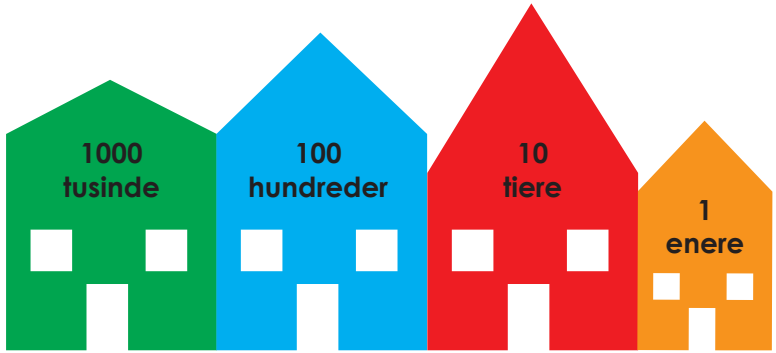

4263

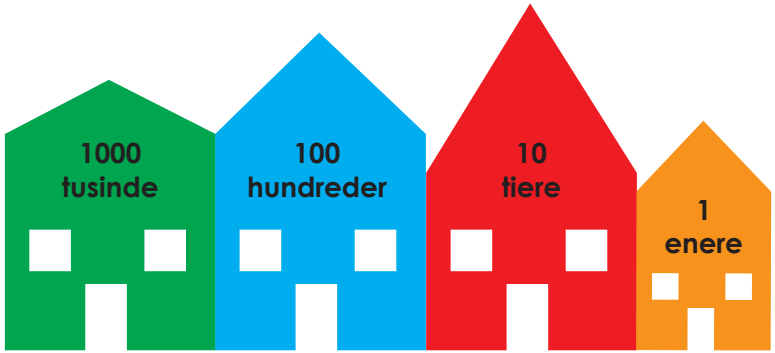

4458

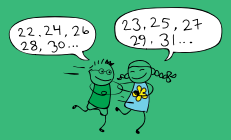

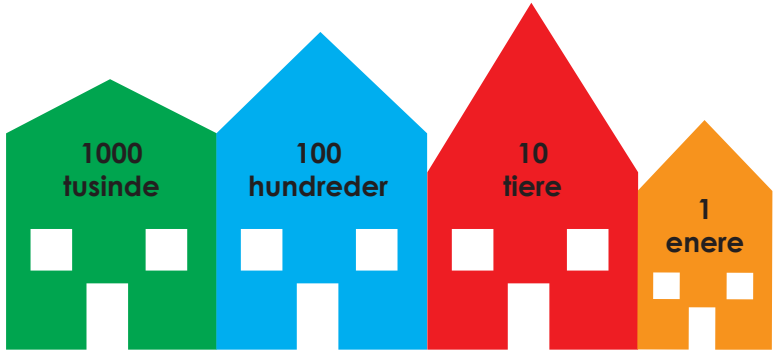

3498

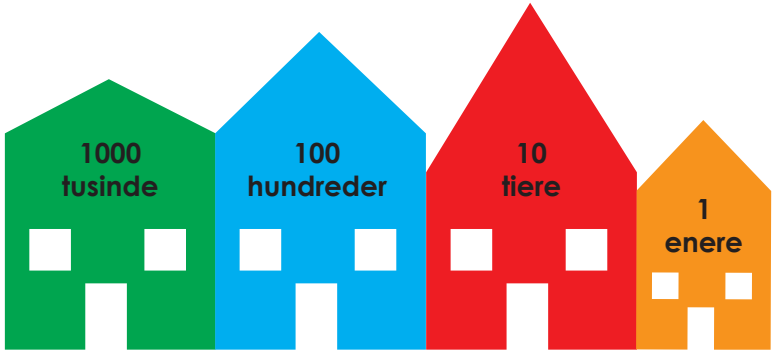

6427

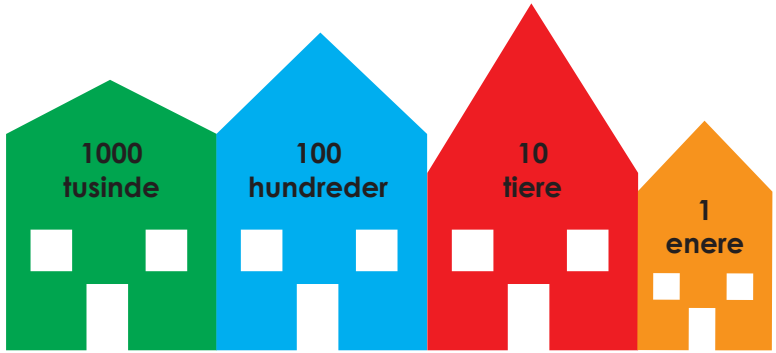

9431

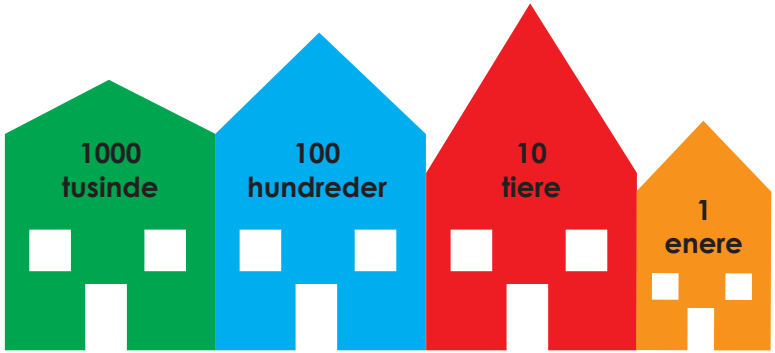

2564

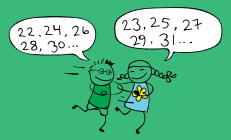

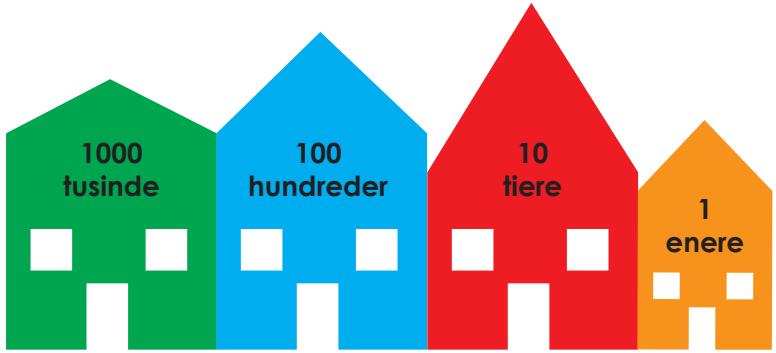

1525

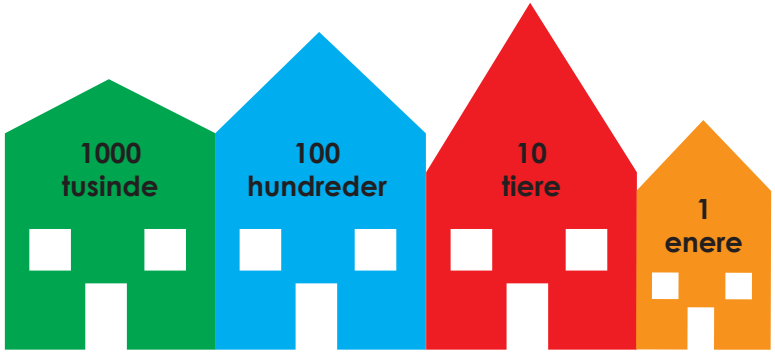

5674

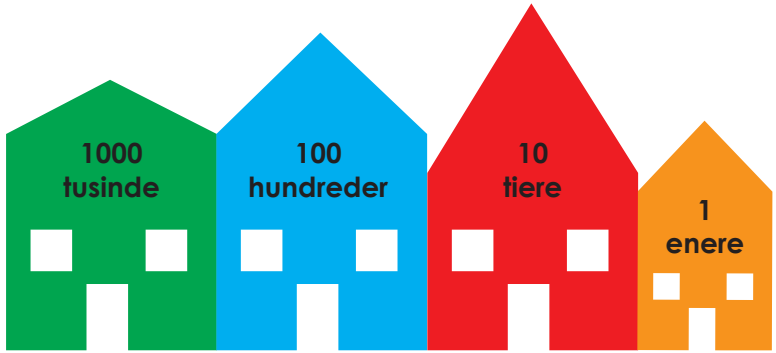

7694

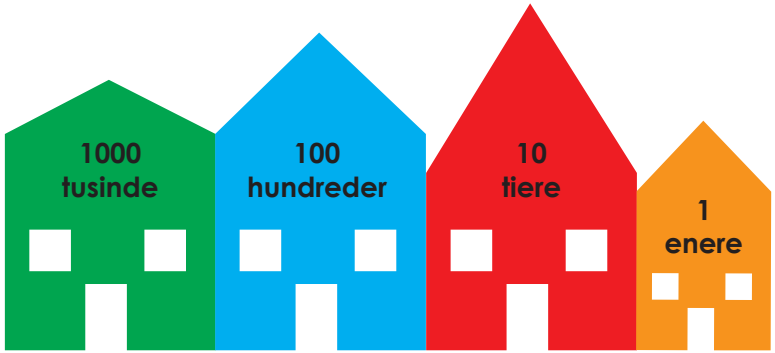

8727

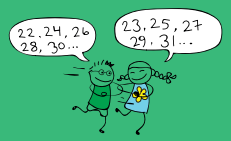

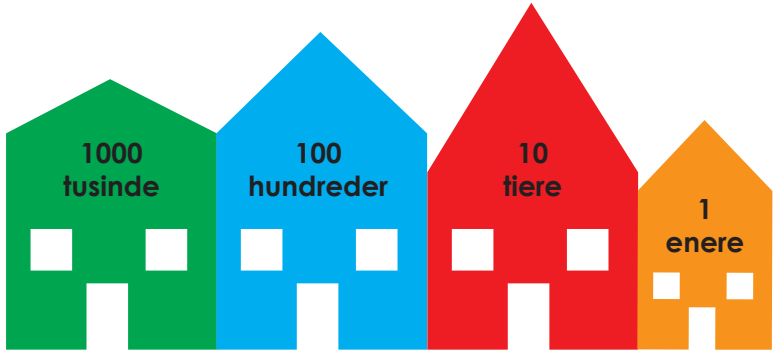

2798

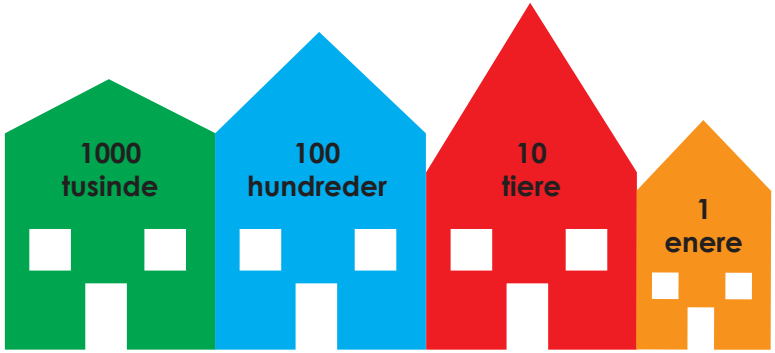

3721

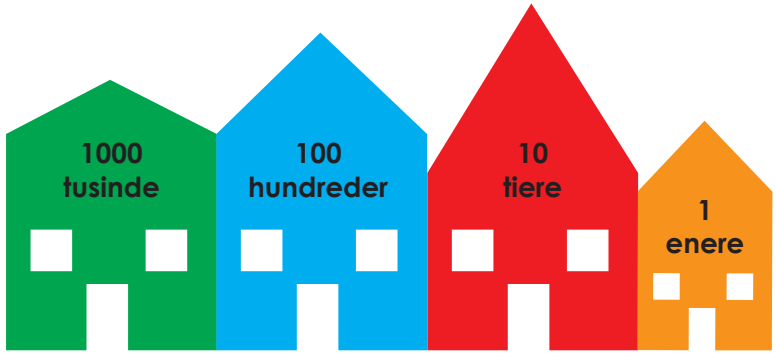

7754

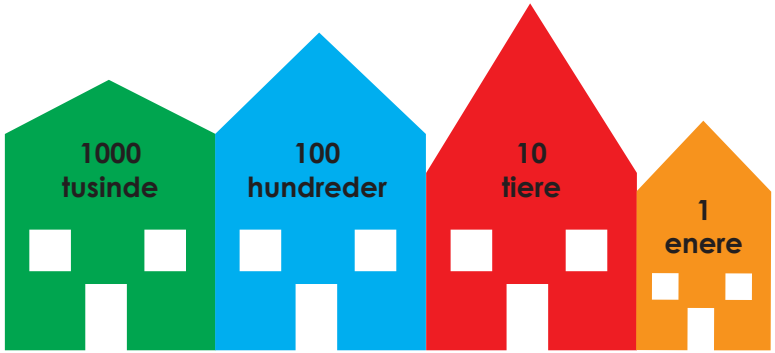

9789

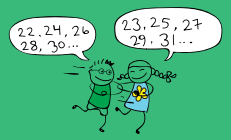

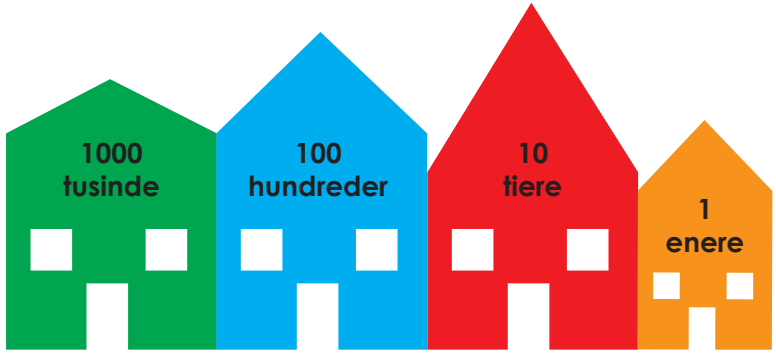

5865

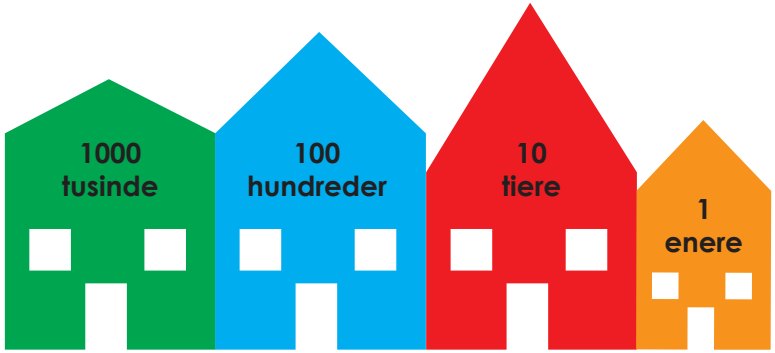

3870

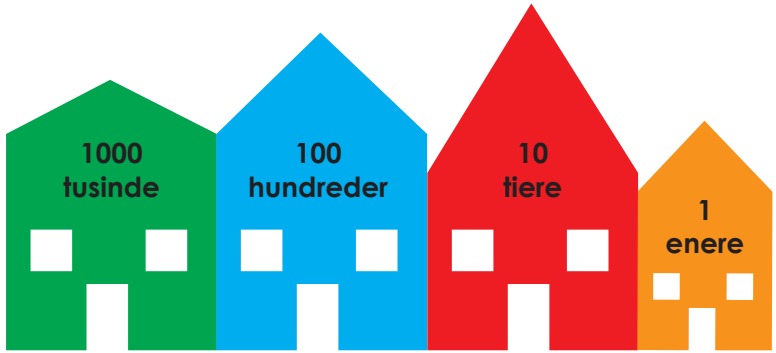

7767

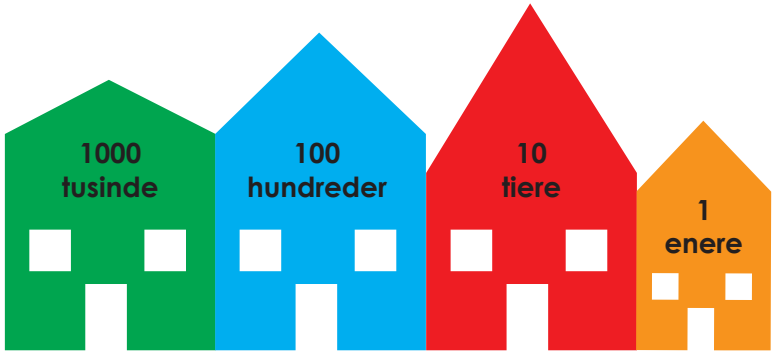

2958

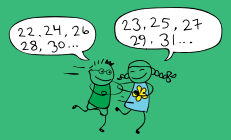

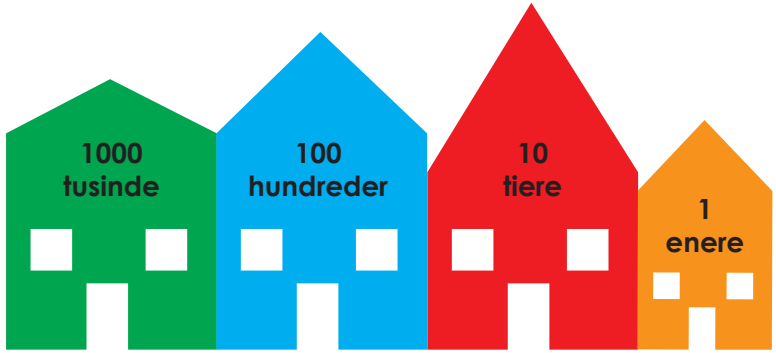
1000
tusinde
100
hundreder
10
tiere
1
enere

9968

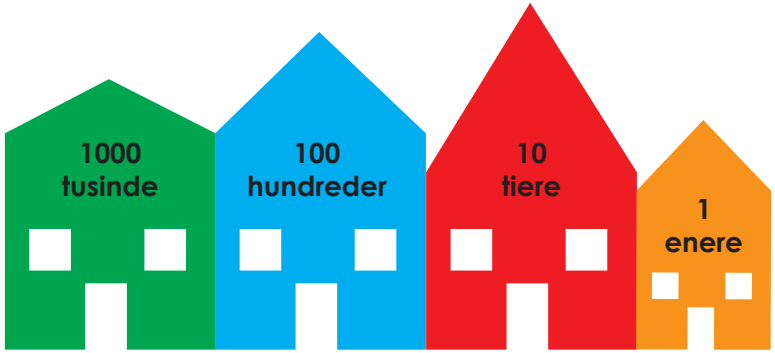
1000
tusinde
100
hundreder
10
tiere
1
enere

2928

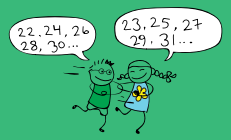
22, 24, 26
28, 30...
23, 25, 27
29, 31...

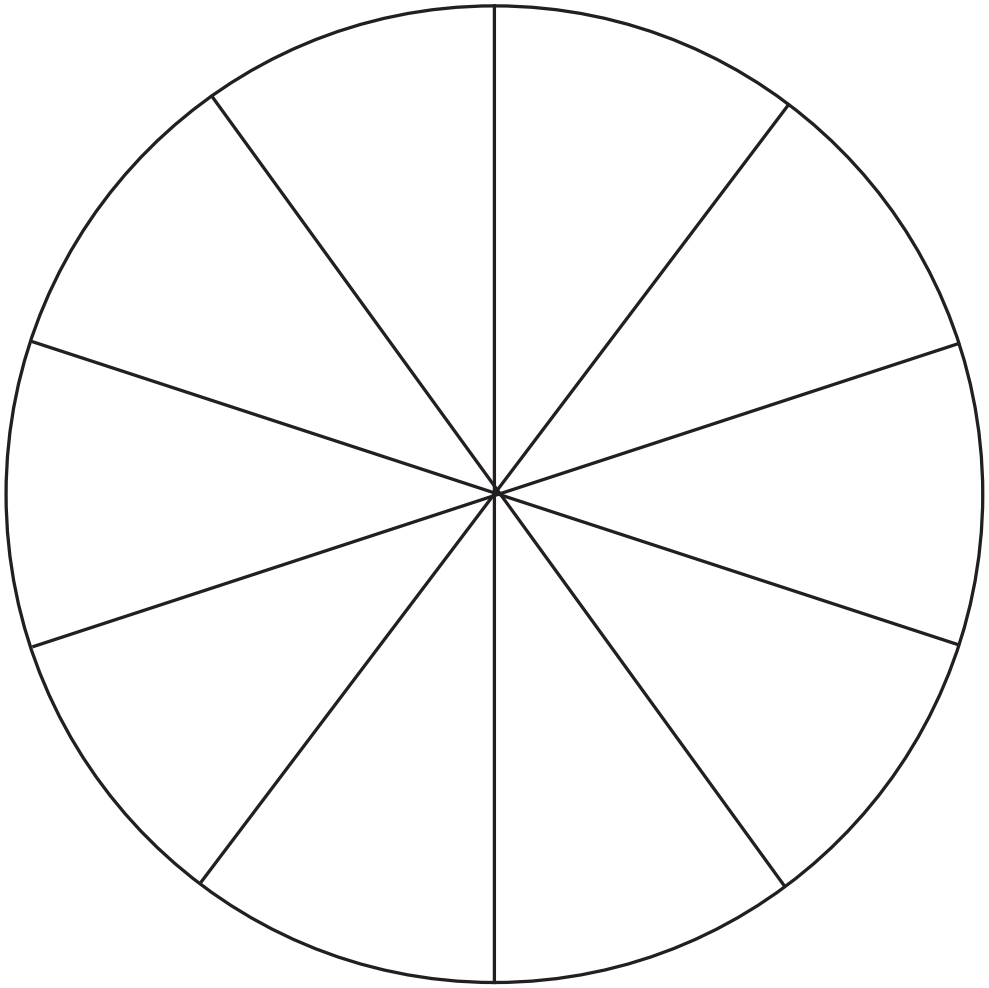

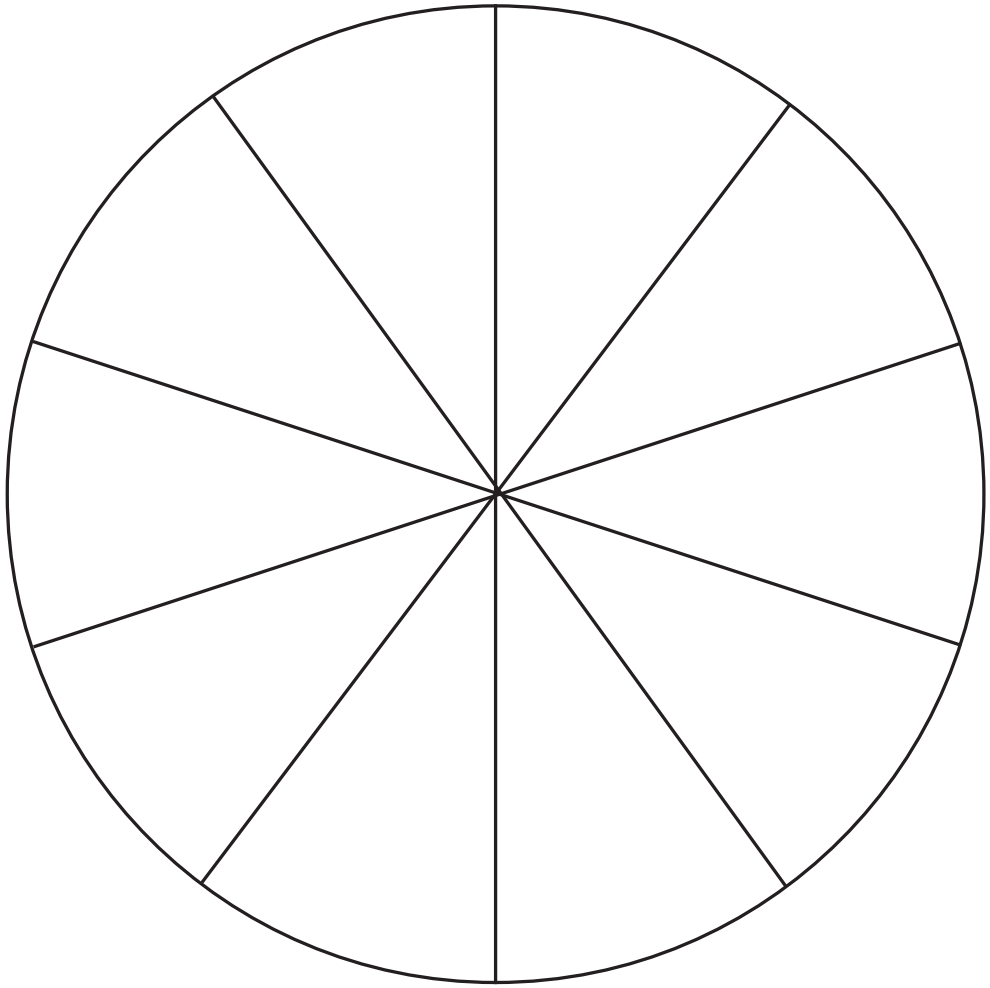

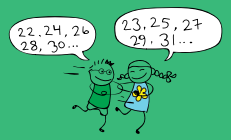
22, 24, 26
28, 30...
23, 25, 27
29, 31...

Cykelhjulet

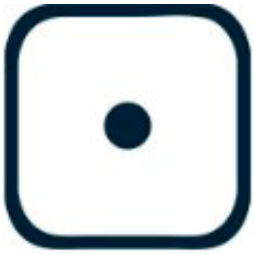	**Ryk 1 kegle frem og** **løs en opgave**
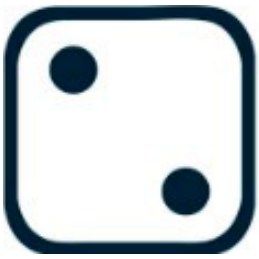	**Lav 2 sprællemænd** 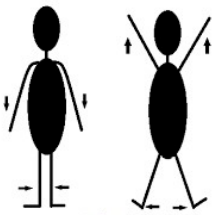
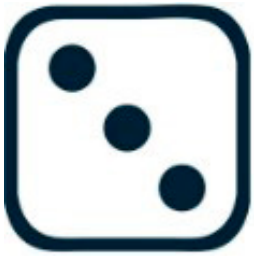	**Ryk 3 kegler TILBAGE og** **løs en opgave**
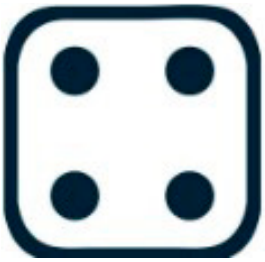	**Lav 4 ”high fives” med hænder og fødder** 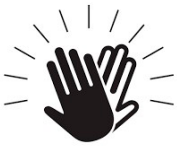
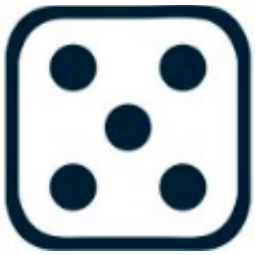	**Ryk 5 kegler frem og** **løs en opgave**
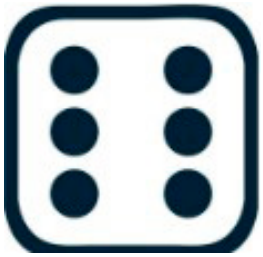	**Tabt tur** 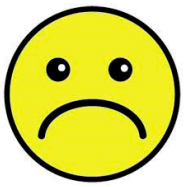

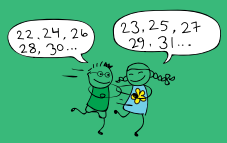